829939

The SAT®

Practice Test #4

Make time to take the practice test.
It is one of the best ways to get ready for the SAT.

After you have taken the practice test, score it right away at **sat.org/scoring**.

This version of the SAT Practice Test is for students who will be taking the digital SAT in nondigital format.

CollegeBoard SAT®

6TSL05

Test begins on the next page.

Reading and Writing

33 QUESTIONS

DIRECTIONS

The questions in this section address a number of important reading and writing skills. Each question includes one or more passages, which may include a table or graph. Read each passage and question carefully, and then choose the best answer to the question based on the passage(s).

All questions in this section are multiple-choice with four answer choices. Each question has a single best answer.

1

The spacecraft OSIRIS-REx briefly made contact with the asteroid 101955 Bennu in 2020. NASA scientist Daniella DellaGiustina reports that despite facing the unexpected obstacle of a surface mostly covered in boulders, OSIRIS-REx successfully _____ a sample of the surface, gathering pieces of it to bring back to Earth.

Which choice completes the text with the most logical and precise word or phrase?

A) attached

B) collected

C) followed

D) replaced

2

Research conducted by planetary scientist Katarina Miljkovic suggests that the Moon's surface may not accurately _____ early impact events. When the Moon was still forming, its surface was softer, and asteroid or meteoroid impacts would have left less of an impression; thus, evidence of early impacts may no longer be present.

Which choice completes the text with the most logical and precise word or phrase?

A) reflect

B) receive

C) evaluate

D) mimic

Unauthorized copying or reuse of any part of this page is illegal.

CONTINUE

3

Handedness, a preferential use of either the right or left hand, typically is easy to observe in humans. Because this trait is present but less _____ in many other animals, animal-behavior researchers often employ tasks specially designed to reveal individual animals' preferences for a certain hand or paw.

Which choice completes the text with the most logical and precise word or phrase?

A) recognizable

B) intriguing

C) significant

D) useful

4

It is by no means _____ to recognize the influence of Dutch painter Hieronymus Bosch on Ali Banisadr's paintings; indeed, Banisadr himself cites Bosch as an inspiration. However, some scholars have suggested that the ancient Mesopotamian poem *Epic of Gilgamesh* may have had a far greater impact on Banisadr's work.

Which choice completes the text with the most logical and precise word or phrase?

A) substantial

B) satisfying

C) unimportant

D) appropriate

Unauthorized copying or reuse of any part of this page is illegal.

CONTINUE

5

The following text is adapted from Susan Glaspell's 1912 short story "'Out There.'" An elderly shop owner is looking at a picture that he recently acquired and hopes to sell.

> It did seem that the picture failed to fit in with the rest of the shop. A persuasive young fellow who claimed he was closing out his stock let the old man have it for what he called a song. It was only a little out-of-the-way store which subsisted chiefly on the framing of pictures. The old man looked around at his views of the city, his pictures of cats and dogs, his flaming bits of landscape. "Don't belong in here," he fumed.
>
> And yet the old man was secretly proud of his acquisition. There was a hidden dignity in his scowling as he shuffled about pondering the least ridiculous place for the picture.

Which choice best states the main purpose of the text?

A) To reveal the shop owner's conflicted feelings about the new picture

B) To convey the shop owner's resentment of the person he got the new picture from

C) To describe the items that the shop owner most highly prizes

D) To explain differences between the new picture and other pictures in the shop

6

The following text is from the 1923 poem "Black Finger" by Angelina Weld Grimké, a Black American writer. A cypress is a type of evergreen tree.

> I have just seen a most beautiful thing,
> Slim and still,
> Against a gold, gold sky,
> A straight black cypress,
> Sensitive,
> Exquisite,
> A black finger
> Pointing upwards.
> Why, beautiful still finger, are you black?
> And why are you pointing upwards?

Which choice best describes the overall structure of the text?

A) The speaker assesses a natural phenomenon, then questions the accuracy of her assessment.

B) The speaker describes a distinctive sight in nature, then ponders what meaning to attribute to that sight.

C) The speaker presents an outdoor scene, then considers a human behavior occurring within that scene.

D) The speaker examines her surroundings, then speculates about their influence on her emotional state.

Unauthorized copying or reuse of any part of this page is illegal.

CONTINUE

7

The following text is from Walt Whitman's 1860 poem "Calamus 24."

> I HEAR it is charged against me that I seek to destroy institutions;
> But really I am neither for nor against institutions
> (What indeed have I in common with them?—Or what with the destruction of them?),
> Only I will establish in the Mannahatta [Manhattan] and in every city of These States, inland and seaboard,
> And in the fields and woods, and above every keel [ship] little or large, that dents the water,
> Without edifices, or rules, or trustees, or any argument,
> The institution of the dear love of comrades.

Which choice best describes the overall structure of the text?

A) The speaker questions an increasingly prevalent attitude, then summarizes his worldview.

B) The speaker regrets his isolation from others, then predicts a profound change in society.

C) The speaker concedes his personal shortcomings, then boasts of his many achievements.

D) The speaker addresses a criticism leveled against him, then announces a grand ambition of his.

8

The mimosa tree evolved in East Asia, where the beetle *Bruchidius terrenus* preys on its seeds. In 1785, mimosa trees were introduced to North America, far from any *B. terrenus*. But evolutionary links between predators and their prey can persist across centuries and continents. Around 2001, *B. terrenus* was introduced in southeastern North America near where botanist Shu-Mei Chang and colleagues had been monitoring mimosa trees. Within a year, 93 percent of the trees had been attacked by the beetles.

Which choice best describes the function of the third sentence in the overall structure of the text?

A) It states the hypothesis that Chang and colleagues had set out to investigate using mimosa trees and *B. terrenus*.

B) It presents a generalization that is exemplified by the discussion of the mimosa trees and *B. terrenus*.

C) It offers an alternative explanation for the findings of Chang and colleagues.

D) It provides context that clarifies why the species mentioned spread to new locations.

Unauthorized copying or reuse of any part of this page is illegal.

CONTINUE

9

Text 1
Conventional wisdom long held that human social systems evolved in stages, beginning with hunter-gatherers forming small bands of members with roughly equal status. The shift to agriculture about 12,000 years ago sparked population growth that led to the emergence of groups with hierarchical structures: associations of clans first, then chiefdoms, and finally, bureaucratic states.

Text 2
In a 2021 book, anthropologist David Graeber and archaeologist David Wengrow maintain that humans have always been socially flexible, alternately forming systems based on hierarchy and collective ones with decentralized leadership. The authors point to evidence that as far back as 50,000 years ago some hunter-gatherers adjusted their social structures seasonally, at times dispersing in small groups but also assembling into communities that included esteemed individuals.

Based on the texts, how would Graeber and Wengrow (Text 2) most likely respond to the "conventional wisdom" presented in Text 1?

A) By conceding the importance of hierarchical systems but asserting the greater significance of decentralized collective societies

B) By disputing the idea that developments in social structures have followed a linear progression through distinct stages

C) By acknowledging that hierarchical roles likely weren't a part of social systems before the rise of agriculture

D) By challenging the assumption that groupings of hunter-gatherers were among the earliest forms of social structure

10

The following text is adapted from Frances Hodgson Burnett's 1911 novel *The Secret Garden*. Mary, a young girl, recently found an overgrown hidden garden.

> Mary was an odd, determined little person, and now she had something interesting to be determined about, she was very much absorbed, indeed. She worked and dug and pulled up weeds steadily, only becoming more pleased with her work every hour instead of tiring of it. It seemed to her like a fascinating sort of play.

Which choice best states the main idea of the text?

A) Mary hides in the garden to avoid doing her chores.

B) Mary is getting bored with pulling up so many weeds in the garden.

C) Mary is clearing out the garden to create a space to play.

D) Mary feels very satisfied when she's taking care of the garden.

Unauthorized copying or reuse of any part of this page is illegal.

CONTINUE

11

The following text is from Ezra Pound's 1909 poem "Hymn III," based on the work of Marcantonio Flaminio.

As a fragile and lovely flower unfolds its gleaming foliage on the breast of the fostering earth, if the dew and the rain draw it forth;
So doth my tender mind flourish, if it be fed with the sweet dew of the fostering spirit,
Lacking this, it beginneth straightway to languish, even as a floweret born upon dry earth, if the dew and the rain tend it not.

Based on the text, in what way is the human mind like a flower?

A) It becomes increasingly vigorous with the passage of time.
B) It draws strength from changes in the weather.
C) It requires proper nourishment in order to thrive.
D) It perseveres despite challenging circumstances.

12

The following text is adapted from Jack London's 1903 novel *The Call of the Wild*. Buck is a sled dog living with John Thornton in Yukon, Canada.

> Thornton alone held [Buck]. The rest of mankind was as nothing. Chance travellers might praise or pet him; but he was cold under it all, and from a too demonstrative man he would get up and walk away. When Thornton's partners, Hans and Pete, arrived on the long-expected raft, Buck refused to notice them till he learned they were close to Thornton; after that he tolerated them in a passive sort of way, accepting favors from them as though he favored them by accepting.

Which choice best states the main idea of the text?

A) Buck has become less social since he began living with Thornton.
B) Buck mistrusts humans and does his best to avoid them.
C) Buck has been especially well liked by most of Thornton's friends.
D) Buck holds Thornton in higher regard than any other person.

Unauthorized copying or reuse of any part of this page is illegal.

CONTINUE

13

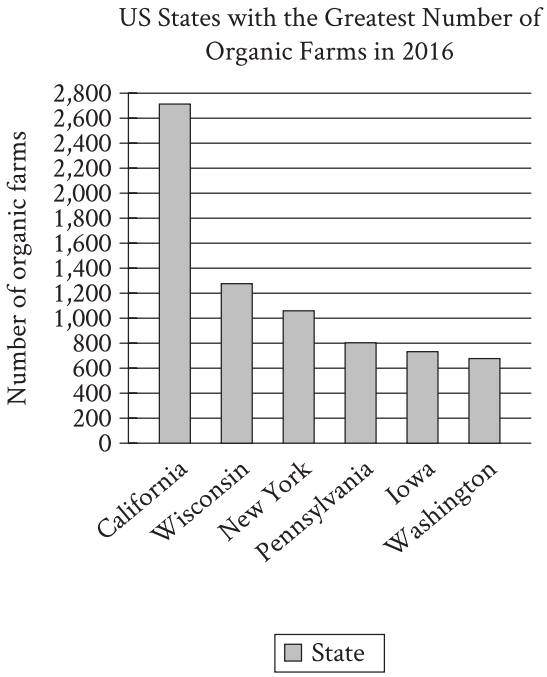

Organic farming is a method of growing food that tries to reduce environmental harm by using natural forms of pest control and avoiding fertilizers made with synthetic materials. Organic farms are still a small fraction of the total farms in the United States, but they have been becoming more popular. According to the US Department of Agriculture, in 2016 California had between 2,600 and 2,800 organic farms and _____

Which choice most effectively uses data from the graph to complete the text?

A) Washington had between 600 and 800 organic farms.

B) New York had fewer than 800 organic farms.

C) Wisconsin and Iowa each had between 1,200 and 1,400 organic farms.

D) Pennsylvania had more than 1,200 organic farms.

14

Biologist Valentina Gómez-Bahamón and her team have investigated two subspecies of the fork-tailed flycatcher bird that live in the same region in Colombia, but one subspecies migrates south for part of the year, and the other doesn't. The researchers found that, due to slight differences in feather shape, the feathers of migratory forked-tailed flycatcher males make a sound during flight that is higher pitched than that made by the feathers of nonmigratory males. The researchers hypothesize that fork-tailed flycatcher females are attracted to the specific sound made by the males of their own subspecies, and that over time the females' preference will drive further genetic and anatomical divergence between the subspecies.

Which finding, if true, would most directly support Gómez-Bahamón and her team's hypothesis?

A) The feathers located on the wings of the migratory fork-tailed flycatchers have a narrower shape than those of the nonmigratory birds, which allows them to fly long distances.

B) Over several generations, the sound made by the feathers of migratory male fork-tailed flycatchers grows progressively higher pitched relative to that made by the feathers of nonmigratory males.

C) Fork-tailed flycatchers communicate different messages to each other depending on whether their feathers create high-pitched or low-pitched sounds.

D) The breeding habits of the migratory and nonmigratory fork-tailed flycatchers remained generally the same over several generations.

Unauthorized copying or reuse of any part of this page is illegal.

CONTINUE

15

Ablation Rates for Three Elements in Cosmic Dust, by Dust Source

Element	SPC	AST	HTC	OCC
iron	20%	28%	90%	98%
potassium	44%	74%	97%	100%
sodium	45%	75%	99%	100%

Earth's atmosphere is bombarded by cosmic dust originating from several sources: short-period comets (SPCs), particles from the asteroid belt (ASTs), Halley-type comets (HTCs), and Oort cloud comets (OCCs). Some of the dust's material vaporizes in the atmosphere in a process called ablation, and the faster the particles move, the higher the rate of ablation. Astrophysicist Juan Diego Carrillo-Sánchez led a team that calculated average ablation rates for elements in the dust (such as iron and potassium) and showed that material in slower-moving SPC or AST dust has a lower rate than the same material in faster-moving HTC or OCC dust. For example, whereas the average ablation rate for iron from AST dust is 28%, the average rate for _____

Which choice most effectively uses data from the table to complete the example?

A) iron from SPC dust is 20%.

B) sodium from OCC dust is 100%.

C) iron from HTC dust is 90%.

D) sodium from AST dust is 75%.

16

Art collectives, like the United States- and Vietnam-based collective The Propeller Group or Cuba's Los Carpinteros, are groups of artists who agree to work together: perhaps for stylistic reasons, or to advance certain shared political ideals, or to help mitigate the costs of supplies and studio space. Regardless of the reasons, art collectives usually involve some collaboration among the artists. Based on a recent series of interviews with various art collectives, an arts journalist claims that this can be difficult for artists who are often used to having sole control over their work.

Which quotation from the interviews best illustrates the journalist's claim?

A) "The first collective I joined included many amazingly talented artists, and we enjoyed each other's company, but because we had a hard time sharing credit and responsibility for our work, the collective didn't last."

B) "We work together, but that doesn't mean that individual projects are equally the work of all of us. Many of our projects are primarily the responsibility of whoever originally proposed the work to the group."

C) "Having worked as a member of a collective for several years, it's sometimes hard to recall what it was like to work alone without the collective's support. But that support encourages my individual expression rather than limits it."

D) "Sometimes an artist from outside the collective will choose to collaborate with us on a project, but all of those projects fit within the larger themes of the work the collective does on its own."

Unauthorized copying or reuse of any part of this page is illegal.

CONTINUE

17

Effects of Mycorrhizal Fungi on 3 Plant Species

Plant species	Mycorrhizal host	Average mass of plants grown in soil containing mycorrhizal fungi (in grams)	Average mass of plants grown in soil treated to kill fungi (in grams)
Corn	yes	15.1	3.8
Marigold	yes	10.2	2.4
Broccoli	no	7.5	7

Mycorrhizal fungi in soil benefits many plants, substantially increasing the mass of some. A student conducted an experiment to illustrate this effect. The student chose three plant species for the experiment, including two that are mycorrhizal hosts (species known to benefit from mycorrhizal fungi) and one nonmycorrhizal species (a species that doesn't benefit from and may even be harmed by mycorrhizal fungi). The student then grew several plants from each species both in soil containing mycorrhizal fungi and in soil that had been treated to kill mycorrhizal and other fungi. After several weeks, the student measured the plants' average mass and was surprised to discover that _____

Which choice most effectively uses data from the table to complete the statement?

A) broccoli grown in soil containing mycorrhizal fungi had a slightly higher average mass than broccoli grown in soil that had been treated to kill fungi.

B) corn grown in soil containing mycorrhizal fungi had a higher average mass than broccoli grown in soil containing mycorrhizal fungi.

C) marigolds grown in soil containing mycorrhizal fungi had a much higher average mass than marigolds grown in soil that had been treated to kill fungi.

D) corn had the highest average mass of all three species grown in soil that had been treated to kill fungi, while marigolds had the lowest.

Unauthorized copying or reuse of any part of this page is illegal.

CONTINUE

18

Several artworks found among the ruins of the ancient Roman city of Pompeii depict a female figure fishing with a cupid nearby. Some scholars have asserted that the figure is the goddess Venus, since she is known to have been linked with cupids in Roman culture, but University of Leicester archaeologist Carla Brain suggests that cupids may have also been associated with fishing generally. The fact that a cupid is shown near the female figure, therefore, _____

Which choice most logically completes the text?

A) is not conclusive evidence that the figure is Venus.

B) suggests that Venus was often depicted fishing.

C) eliminates the possibility that the figure is Venus.

D) would be difficult to account for if the figure is not Venus.

19

Literary agents estimate that more than half of all nonfiction books credited to a celebrity or other public figure are in fact written by ghostwriters, professional authors who are paid to write other _____ but whose names never appear on book covers.

Which choice completes the text so that it conforms to the conventions of Standard English?

A) people's stories

B) peoples story's

C) peoples stories

D) people's story's

20

Like other amphibians, the wood frog (*Rana sylvatica*) is unable to generate its own heat, so during periods of subfreezing temperatures, it _____ by producing large amounts of glucose, a sugar that helps prevent damaging ice from forming inside its cells.

Which choice completes the text so that it conforms to the conventions of Standard English?

A) had survived

B) survived

C) would survive

D) survives

21

After a spate of illnesses as a child, Wilma Rudolph was told she might never walk again. Defying all odds, Rudolph didn't just walk, she _____ the 1960 Summer Olympics in Rome, she won both the 100- and 200-meter dashes and clinched first place for her team in the 4×100-meter relay, becoming the first US woman to win three gold medals in a single Olympics.

Which choice completes the text so that it conforms to the conventions of Standard English?

A) ran—fast—during

B) ran—fast during

C) ran—fast, during

D) ran—fast. During

Unauthorized copying or reuse of any part of this page is illegal.

CONTINUE

22

In many of her landscape paintings from the 1970s and 1980s, Lebanese American artist Etel Adnan worked to capture the essence of California's fog-shrouded Mount Tamalpais region through abstraction, using splotches of color to represent the area's features. Interestingly, the triangle representing the mountain itself _____ among the few defined figures in her paintings.

Which choice completes the text so that it conforms to the conventions of Standard English?

A) are
B) have been
C) were
D) is

23

Seneca sculptor Marie Watt's blanket art comes in a range of shapes and sizes. In 2004, Watt sewed strips of blankets together to craft a 10-by-13-inch _____ in 2014, she arranged folded blankets into two large stacks and then cast them in bronze, creating two curving 18-foot-tall blue-bronze pillars.

Which choice completes the text so that it conforms to the conventions of Standard English?

A) sampler later,
B) sampler;
C) sampler,
D) sampler, later,

24

African American Percy Julian was a scientist and entrepreneur whose work helped people around the world to see. Named in 1999 as one of the greatest achievements by a US chemist in the past hundred years, _____ led to the first mass-produced treatment for glaucoma.

Which choice completes the text so that it conforms to the conventions of Standard English?

A) Julian synthesized the alkaloid physostigmine in 1935; it
B) in 1935 Julian synthesized the alkaloid physostigmine, which
C) Julian's 1935 synthesis of the alkaloid physostigmine
D) the alkaloid physostigmine was synthesized by Julian in 1935 and

25

The Arctic-Alpine Botanic Garden in Norway and the Jardim Botânico of Rio de Janeiro in Brazil are two of many botanical gardens around the world dedicated to growing diverse plant _____ fostering scientific research; and educating the public about plant conservation.

Which choice completes the text so that it conforms to the conventions of Standard English?

A) species, both native and nonnative,
B) species, both native and nonnative;
C) species; both native and nonnative,
D) species both native and nonnative,

Unauthorized copying or reuse of any part of this page is illegal.

CONTINUE

26

Sociologist Alton Okinaka sits on the review board tasked with adding new sites to the Hawai‘i Register of Historic Places, which includes Pi‘ilanihale Heiau and the ‘Ōpaeka‘a Road Bridge. Okinaka doesn't make such decisions _____ all historical designations must be approved by a group of nine other experts from the fields of architecture, archaeology, history, and Hawaiian culture.

Which choice completes the text so that it conforms to the conventions of Standard English?

A) single-handedly, however;
B) single-handedly; however,
C) single-handedly, however,
D) single-handedly however

27

In 1968, US Congressman John Conyers introduced a bill to establish a national holiday in honor of Dr. Martin Luther King Jr. The bill didn't make it to a vote, but Conyers was determined. He teamed up with Shirley Chisholm, the first Black woman to be elected to Congress, and they resubmitted the bill every session for the next fifteen years. _____ in 1983, the bill passed.

Which choice completes the text with the most logical transition?

A) Instead,
B) Likewise,
C) Finally,
D) Additionally,

28

Geoscientists have long considered Hawaii's Mauna Loa volcano to be Earth's largest shield volcano by volume, measuring approximately 74,000 cubic kilometers. _____ according to a 2020 study by local geoscientist Michael Garcia, Hawaii's Pūhāhonu shield volcano is significantly larger, boasting a volume of about 148,000 cubic kilometers.

Which choice completes the text with the most logical transition?

A) Secondly,
B) Consequently,
C) Moreover,
D) However,

29

Samuel Coleridge-Taylor was a prominent classical music composer from England who toured the US three times in the early 1900s. The child of a West African father and an English mother, Coleridge-Taylor emphasized his mixed-race ancestry. For example, he referred to himself as Anglo-African. _____ he incorporated the sounds of traditional African music into his classical music compositions.

Which choice completes the text with the most logical transition?

A) In addition,
B) Actually,
C) However,
D) Regardless,

Unauthorized copying or reuse of any part of this page is illegal.

CONTINUE

30

In 2019, researcher Patricia Jurado Gonzalez and food historian Nawal Nasrallah prepared a stew from a 4,000-year-old recipe found on a Mesopotamian clay tablet. When they tasted the dish, known as *pašrūtum* ("unwinding"), they found that it had a mild taste and inspired a sense of calm. _____ the researchers, knowing that dishes were sometimes named after their intended effects, theorized that the dish's name, "unwinding," referred to its function: to help ancient diners relax.

Which choice completes the text with the most logical transition?

A) Therefore,

B) Alternately,

C) Nevertheless,

D) Likewise,

31

While researching a topic, a student has taken the following notes:

- Chemical leavening agents cause carbon dioxide to be released within a liquid batter, making the batter rise as it bakes.
- Baking soda and baking powder are chemical leavening agents.
- Baking soda is pure sodium bicarbonate.
- To produce carbon dioxide, baking soda needs to be mixed with liquid and an acidic ingredient such as honey.
- Baking powder is a mixture of sodium bicarbonate and an acid.
- To produce carbon dioxide, baking powder needs to be mixed with liquid but not with an acidic ingredient.

The student wants to emphasize a difference between baking soda and baking powder. Which choice most effectively uses relevant information from the notes to accomplish this goal?

A) To make batters rise, bakers use chemical leavening agents such as baking soda and baking powder.

B) Baking soda and baking powder are chemical leavening agents that, when mixed with other ingredients, cause carbon dioxide to be released within a batter.

C) Baking soda is pure sodium bicarbonate, and honey is a type of acidic ingredient.

D) To produce carbon dioxide within a liquid batter, baking soda needs to be mixed with an acidic ingredient, whereas baking powder does not.

Unauthorized copying or reuse of any part of this page is illegal.

CONTINUE

32

While researching a topic, a student has taken the following notes:

- Soo Sunny Park is a Korean American artist who uses light as her primary medium of expression.
- She created her work *Unwoven Light* in 2013.
- *Unwoven Light* featured a chain-link fence fitted with iridescent plexiglass tiles.
- When light passed through the fence, colorful prisms formed.

The student wants to describe *Unwoven Light* to an audience unfamiliar with Soo Sunny Park. Which choice most effectively uses relevant information from the notes to accomplish this goal?

A) Park's 2013 installation *Unwoven Light*, which included a chain-link fence and iridescent tiles made from plexiglass, featured light as its primary medium of expression.

B) Korean American light artist Soo Sunny Park created *Unwoven Light* in 2013.

C) The chain-link fence in Soo Sunny Park's *Unwoven Light* was fitted with tiles made from iridescent plexiglass.

D) In *Unwoven Light*, a 2013 work by Korean American artist Soo Sunny Park, light formed colorful prisms as it passed through a fence Park had fitted with iridescent tiles.

33

While researching a topic, a student has taken the following notes:

- Cambodia's Angkor Wat was built in the 1100s to honor the Hindu god Vishnu.
- It has been a Buddhist temple since the sixteenth century.
- Decorrelation stretch analysis is a novel digital imaging technique that enhances the contrast between colors in a photograph.
- Archaeologist Noel Hidalgo Tan applied decorrelation stretch analysis to photographs he had taken of Angkor Wat's plaster walls.
- Tan's analysis revealed hundreds of images unknown to researchers.

The student wants to present Tan's research to an audience unfamiliar with Angkor Wat. Which choice most effectively uses relevant information from the notes to accomplish this goal?

A) Tan photographed Angkor Wat's plaster walls and then applied decorrelation stretch analysis to the photographs.

B) Decorrelation stretch analysis is a novel digital imaging technique that Tan used to enhance the contrast between colors in a photograph.

C) Using a novel digital imaging technique, Tan revealed hundreds of images hidden on the walls of Angkor Wat, a Cambodian temple.

D) Built to honor a Hindu god before becoming a Buddhist temple, Cambodia's Angkor Wat concealed hundreds of images on its plaster walls.

STOP

If you finish before time is called, you may check your work on this module only. Do not turn to any other module in the test.

Unauthorized copying or reuse of any part of this page is illegal.

Reading and Writing

33 QUESTIONS

DIRECTIONS

The questions in this section address a number of important reading and writing skills. Each question includes one or more passages, which may include a table or graph. Read each passage and question carefully, and then choose the best answer to the question based on the passage(s).

All questions in this section are multiple-choice with four answer choices. Each question has a single best answer.

1

The fashion resale market, in which consumers purchase secondhand clothing from stores and online sellers, generated nearly $30 billion globally in 2019. Expecting to see continued growth, some analysts _____ that revenues will more than double by 2028.

Which choice completes the text with the most logical and precise word or phrase?

A) produced

B) denied

C) worried

D) predicted

2

Artificially delivering biomolecules to plant cells is an important component of protecting plants from pathogens, but it is difficult to transmit biomolecules through the layers of the plant cell wall. Markita del Carpio Landry and her colleagues have shown that it may be possible to _____ this problem by transmitting molecules through carbon nanotubes, which can cross cell walls.

Which choice completes the text with the most logical and precise word or phrase?

A) conceptualize

B) neglect

C) illustrate

D) overcome

Unauthorized copying or reuse of any part of this page is illegal.

3

Particle physicists like Ayana Holloway Arce and Aida El-Khadra spend much of their time _____ what is invisible to the naked eye: using sophisticated technology, they closely examine the behavior of subatomic particles, the smallest detectable parts of matter.

Which choice completes the text with the most logical and precise word or phrase?

A) selecting
B) inspecting
C) creating
D) deciding

4

Anthropologist Kristian J. Carlson and colleagues examined the fossilized clavicle and shoulder bones of a 3.6-million-year-old early hominin known as "Little Foot." They found that these bones were _____ the clavicle and shoulder bones of modern apes that are frequent climbers, such as gorillas and chimpanzees, suggesting that Little Foot had adapted to life in the trees.

Which choice completes the text with the most logical and precise word or phrase?

A) surpassed by
B) comparable to
C) independent of
D) obtained from

5

Rydra Wong, the protagonist of Samuel R. Delany's 1966 novel *Babel-17*, is a poet, an occupation which, in Delany's work, is not _____: nearly a dozen of the characters that populate his novels are poets or writers.

Which choice completes the text with the most logical and precise word or phrase?

A) infallible
B) atypical
C) lucrative
D) tedious

6

For a 2020 exhibition, photographer and neurobiologist Okunola Jeyifous _____ a series of new images based on a series of alphabet posters from the 1970s known as the "Black ABCs," which featured Black children from Chicago. Jeyifous photographed the now-adult models and layered the photos over magnified images of the models' cells, resulting in what he called "micro and macro portraiture."

Which choice completes the text with the most logical and precise word or phrase?

A) validated
B) created
C) challenged
D) restored

Unauthorized copying or reuse of any part of this page is illegal.

CONTINUE

7

In addition to being an accomplished psychologist himself, Francis Cecil Sumner was a _____ increasing the opportunity for Black students to study psychology, helping to found the psychology department at Howard University, a historically Black university, in 1930.

Which choice completes the text with the most logical and precise word or phrase?

A) proponent of

B) supplement to

C) beneficiary of

D) distraction for

8

Whether the reign of a French monarch such as Hugh Capet or Henry I was historically consequential or relatively uneventful, its trajectory was shaped by questions of legitimacy and therefore cannot be understood without a corollary understanding of the factors that allowed the monarch to _____ his right to hold the throne.

Which choice completes the text with the most logical and precise word or phrase?

A) reciprocate

B) annotate

C) buttress

D) disengage

Unauthorized copying or reuse of any part of this page is illegal.

CONTINUE

9

Some bird species don't raise their own chicks. Instead, adult females lay their eggs in other nests, next to another bird species' own eggs. Female cuckoos have been seen quickly laying eggs in the nests of other bird species when those birds are out looking for food. After the eggs hatch, the noncuckoo parents will typically raise the cuckoo chicks as if they were their own offspring, even if the cuckoos look very different from the other chicks.

Which choice best describes the function of the underlined sentence in the text as a whole?

A) It introduces a physical feature of female cuckoos that is described later in the text.

B) It describes the appearance of the cuckoo nests mentioned earlier in the text.

C) It offers a detail about how female cuckoos carry out the behavior discussed in the text.

D) It explains how other birds react to the female cuckoo behavior discussed in the text.

10

Cats can judge unseen people's positions in space by the sound of their voices and thus react with surprise when the same person calls to them from two different locations in a short span of time. Saho Takagi and colleagues reached this conclusion by measuring cats' levels of surprise based on their ear and head movements while the cats heard recordings of their owners' voices from two speakers spaced far apart. Cats exhibited a low level of surprise when owners' voices were played twice from the same speaker, but they showed a high level of surprise when the voice was played once each from the two different speakers.

According to the text, how did the researchers determine the level of surprise displayed by the cats in the study?

A) They watched how each cat moved its ears and head.

B) They examined how each cat reacted to the voice of a stranger.

C) They studied how each cat physically interacted with its owner.

D) They tracked how each cat moved around the room.

Unauthorized copying or reuse of any part of this page is illegal.

CONTINUE

11

A student performs an experiment testing her hypothesis that a slightly acidic soil environment is more beneficial for the growth of the plant *Brassica rapa parachinensis* (a vegetable commonly known as choy sum) than a neutral soil environment. She plants sixteen seeds of choy sum in a mixture of equal amounts of coffee grounds (which are highly acidic) and potting soil and another sixteen seeds in potting soil without coffee grounds as the control for the experiment. The two groups of seeds were exposed to the same growing conditions and monitored for three weeks.

Which finding, if true, would most directly weaken the student's hypothesis?

A) The choy sum planted in the soil without coffee grounds were significantly taller at the end of the experiment than the choy sum planted in the mixture of soil and coffee grounds.

B) The choy sum grown in the soil without coffee grounds weighed significantly less at the end of the experiment than the choy sum grown in the mixture of soil and coffee grounds.

C) The choy sum seeds planted in the soil without coffee grounds sprouted significantly later in the experiment than did the seeds planted in the mixture of soil and coffee grounds.

D) Significantly fewer of the choy sum seeds planted in the soil without coffee grounds sprouted plants than did the seeds planted in the mixture of soil and coffee grounds.

12

"The Young Girl" is a 1920 short story by Katherine Mansfield. In the story, the narrator takes an unnamed seventeen-year-old girl and her younger brother out for a meal. In describing the teenager, Mansfield frequently contrasts the character's pleasant appearance with her unpleasant attitude, as when Mansfield writes of the teenager, _____

Which quotation from "The Young Girl" most effectively illustrates the claim?

A) "I heard her murmur, 'I can't bear flowers on a table.' They had evidently been giving her intense pain, for she positively closed her eyes as I moved them away."

B) "While we waited she took out a little, gold powder-box with a mirror in the lid, shook the poor little puff as though she loathed it, and dabbed her lovely nose."

C) "I saw, after that, she couldn't stand this place a moment longer, and, indeed, she jumped up and turned away while I went through the vulgar act of paying for the tea."

D) "She didn't even take her gloves off. She lowered her eyes and drummed on the table. When a faint violin sounded she winced and bit her lip again. Silence."

Unauthorized copying or reuse of any part of this page is illegal.

CONTINUE

13

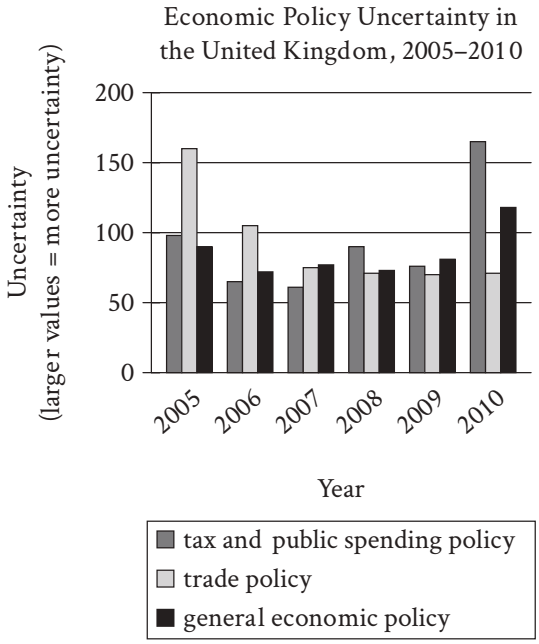

High levels of public uncertainty about which economic policies a country will adopt can make planning difficult for businesses, but measures of such uncertainty have not tended to be very detailed. Recently, however, economist Sandile Hlatshwayo analyzed trends in news reports to derive measures not only for general economic policy uncertainty but also for uncertainty related to specific areas of economic policy, like tax or trade policy. One revelation of her work is that a general measure may not fully reflect uncertainty about specific areas of policy, as in the case of the United Kingdom, where general economic policy uncertainty _____

Which choice most effectively uses data from the graph to illustrate the claim?

A) aligned closely with uncertainty about tax and public spending policy in 2005 but differed from uncertainty about tax and public spending policy by a large amount in 2009.

B) was substantially lower than uncertainty about tax and public spending policy each year from 2005 to 2010.

C) reached its highest level between 2005 and 2010 in the same year that uncertainty about trade policy and tax and public spending policy reached their lowest levels.

D) was substantially lower than uncertainty about trade policy in 2005 and substantially higher than uncertainty about trade policy in 2010.

Unauthorized copying or reuse of any part of this page is illegal.

CONTINUE

14

Linguist Deborah Tannen has cautioned against framing contentious issues in terms of two highly competitive perspectives, such as pro versus con. According to Tannen, this debate-driven approach can strip issues of their complexity and, when used in front of an audience, can be less informative than the presentation of multiple perspectives in a noncompetitive format. To test Tannen's hypothesis, students conducted a study in which they showed participants one of three different versions of local news commentary about the same issue. Each version featured a debate between two commentators with opposing views, a panel of three commentators with various views, or a single commentator.

Which finding from the students' study, if true, would most strongly support Tannen's hypothesis?

A) On average, participants perceived commentators in the debate as more knowledgeable about the issue than commentators in the panel.

B) On average, participants perceived commentators in the panel as more knowledgeable about the issue than the single commentator.

C) On average, participants who watched the panel correctly answered more questions about the issue than those who watched the debate or the single commentator did.

D) On average, participants who watched the single commentator correctly answered more questions about the issue than those who watched the debate did.

15

King Lear is a circa 1606 play by William Shakespeare. In the play, the character of King Lear attempts to test his three daughters' devotion to him. He later expresses regret for his actions, as is evident when he _____

Which choice most effectively uses a quotation from *King Lear* to illustrate the claim?

A) says of himself, "I am a man / more sinned against than sinning."

B) says during a growing storm, "This tempest will not give me leave to ponder / On things would hurt me more."

C) says to himself while striking his head, "Beat at this gate that let thy folly in / And thy dear judgement out!"

D) says of himself, "I will do such things— / What they are yet, I know not; but they shall be / The terrors of the earth!"

16

Many of William Shakespeare's tragedies address broad themes that still appeal to today's audiences. For instance, *Romeo and Juliet*, which is set in the Italy of Shakespeare's time, tackles the themes of parents versus children and love versus hate, and the play continues to be read and produced widely around the world. But understanding Shakespeare's so-called history plays can require a knowledge of several centuries of English history. Consequently, _____

Which choice most logically completes the text?

A) many theatergoers and readers today are likely to find Shakespeare's history plays less engaging than the tragedies.

B) some of Shakespeare's tragedies are more relevant to today's audiences than twentieth-century plays.

C) *Romeo and Juliet* is the most thematically accessible of all Shakespeare's tragedies.

D) experts in English history tend to prefer Shakespeare's history plays to his other works.

Unauthorized copying or reuse of any part of this page is illegal.

CONTINUE

17

Ancestral Puebloans, the civilization from which present-day Pueblo tribes descended, emerged as early as 1500 B.C.E. in an area of what is now the southwestern United States and dispersed suddenly in the late 1200s C.E., abandoning established villages with systems for farming crops and turkeys. Recent analysis comparing turkey remains at Mesa Verde, one such village in southern Colorado, to samples from modern turkey populations in the Rio Grande Valley of north central New Mexico determined that the latter birds descended in part from turkeys cultivated at Mesa Verde, with shared genetic markers appearing only after 1280. Thus, researchers concluded that _____

Which choice most logically completes the text?

A) conditions of the terrains in the Rio Grande Valley and Mesa Verde had greater similarities in the past than they do today.

B) some Ancestral Puebloans migrated to the Rio Grande Valley in the late 1200s and carried farming practices with them.

C) Indigenous peoples living in the Rio Grande Valley primarily planted crops and did not cultivate turkeys before 1280.

D) the Ancestral Puebloans of Mesa Verde likely adopted the farming practices of Indigenous peoples living in other regions.

18

One challenge when researching whether holding elected office changes a person's behavior is the problem of ensuring that the experiment has an appropriate control group. To reveal the effect of holding office, researchers must compare people who hold elected office with people who do not hold office but who are otherwise similar to the office-holders. Since researchers are unable to control which politicians win elections, they therefore _____

Which choice most logically completes the text?

A) struggle to find valid data about the behavior of politicians who do not currently hold office.

B) can only conduct valid studies with people who have previously held office rather than people who presently hold office.

C) should select a control group of people who differ from office holders in several significant ways.

D) will find it difficult to identify a group of people who can function as an appropriate control group for their studies.

19

In his groundbreaking book *Bengali Harlem and the Lost Histories of South Asian America*, Vivek Bald uses newspaper articles, census records, ships' logs, and memoirs to tell the _____ who made New York City their home in the early twentieth century.

Which choice completes the text so that it conforms to the conventions of Standard English?

A) story's of the South Asian immigrants

B) story's of the South Asian immigrants'

C) stories of the South Asian immigrants

D) stories' of the South Asian immigrant's

Unauthorized copying or reuse of any part of this page is illegal.

CONTINUE

20

In her two major series "Memory Test" and "Autobiography," painter Howardena Pindell explored themes _____ healing, self-discovery, and memory by cutting and sewing back together pieces of canvas and inserting personal artifacts, such as postcards, into some of the paintings.

Which choice completes the text so that it conforms to the conventions of Standard English?

A) of
B) of,
C) of—
D) of:

21

Both Sona Charaipotra, an Indian American, and Dhonielle Clayton, an African American, grew up frustrated by the lack of diverse characters in books for young people. In 2011, these two writers joined forces to found CAKE Literary, a book packaging _____ specializes in the creation and promotion of stories told from diverse perspectives for children and young adults.

Which choice completes the text so that it conforms to the conventions of Standard English?

A) company,
B) company that
C) company
D) company, that

22

A study led by scientist Rebecca Kirby at the University of Wisconsin–Madison found that black bears that eat human food before hibernation have increased levels of a rare carbon isotope, _____ due to the higher ^{13}C levels in corn and cane sugar. Bears with these elevated levels were also found to have much shorter hibernation periods on average.

Which choice completes the text so that it conforms to the conventions of Standard English?

A) carbon-13, (^{13}C)
B) carbon-13 (^{13}C)
C) carbon-13, (^{13}C),
D) carbon-13 (^{13}C),

23

In 2010, archaeologist Noel Hidalgo Tan was visiting the twelfth-century temple of Angkor Wat in Cambodia when he noticed markings of red paint on the temple _____ the help of digital imaging techniques, he discovered the markings to be part of an elaborate mural containing over 200 paintings.

Which choice completes the text so that it conforms to the conventions of Standard English?

A) walls, with
B) walls with
C) walls so with
D) walls. With

Unauthorized copying or reuse of any part of this page is illegal.

CONTINUE

24

Working from an earlier discovery of Charpentier's, chemists Emmanuelle Charpentier and Jennifer Doudna—winners of the 2020 Nobel Prize in Chemistry—re-created and then reprogrammed the so-called "genetic scissors" of a species of DNA-cleaving bacteria _____ a tool that is revolutionizing the field of gene technology.

Which choice completes the text so that it conforms to the conventions of Standard English?

A) to forge
B) forging
C) forged
D) and forging

25

In 2016, engineer Vanessa Galvez oversaw the installation of 164 bioswales, vegetated channels designed to absorb and divert stormwater, along the streets of Queens, New York. By reducing the runoff flowing into city sewers, _____

Which choice completes the text so that it conforms to the conventions of Standard English?

A) the mitigation of both street flooding and the resulting pollution of nearby waterways has been achieved by bioswales.
B) the bioswales have mitigated both street flooding and the resulting pollution of nearby waterways.
C) the bioswales' mitigation of both street flooding and the resulting pollution of nearby waterways has been achieved.
D) both street flooding and the resulting pollution of nearby waterways have been mitigated by bioswales.

26

A study published by Rice University geoscientist Ming Tang in 2019 offers a new explanation for the origin of Earth's _____ structures called arcs, towering ridges that form when a dense oceanic plate subducts under a less dense continental plate, melts in the mantle below, and then rises and bursts through the continental crust above.

Which choice completes the text so that it conforms to the conventions of Standard English?

A) continents geological
B) continents: geological
C) continents; geological
D) continents. Geological

Unauthorized copying or reuse of any part of this page is illegal.

CONTINUE

27

During a 2021 launch, Rocket Labs' Electron rocket experienced an unexpected failure: its second-stage booster shut down suddenly after ignition. _____ instead of downplaying the incident, Rocket Labs' CEO publicly acknowledged what happened and apologized for the loss of the rocket's payload, which had consisted of two satellites.

Which choice completes the text with the most logical transition?

A) Afterward,

B) Additionally,

C) Indeed,

D) Similarly,

28

When soil becomes contaminated by toxic metals, it can be removed from the ground and disposed of in a landfill. _____ contaminated soil can be detoxified via phytoremediation: plants that can withstand high concentrations of metals absorb the pollutants and store them in their shoots, which are then cut off and safely disposed of, preserving the health of the plants.

Which choice completes the text with the most logical transition?

A) Alternatively,

B) Specifically,

C) For example,

D) As a result,

29

While researching a topic, a student has taken the following notes:

- The calendar used by most of the world (the Gregorian calendar) has 365 days.
- Because 365 days can't be divided evenly by 7 (the number of days in a week), calendar dates fall on a different day of the week each year.
- The Hanke-Henry permanent calendar, developed as an alternative to the Gregorian calendar, has 364 days.
- Because 364 can be divided evenly by 7, calendar dates fall on the same day of the week each year, which supports more predictable scheduling.

The student wants to explain an advantage of the Hanke-Henry calendar. Which choice most effectively uses relevant information from the notes to accomplish this goal?

A) The Gregorian calendar has 365 days, which is one day longer than the Hanke-Henry permanent calendar.

B) Adopting the Hanke-Henry permanent calendar would help solve a problem with the Gregorian calendar.

C) Designed so calendar dates would occur on the same day of the week each year, the Hanke-Henry calendar supports more predictable scheduling than does the Gregorian calendar.

D) The Hanke-Henry permanent calendar was developed as an alternative to the Gregorian calendar, which is currently the most-used calendar in the world.

Unauthorized copying or reuse of any part of this page is illegal.

30

While researching a topic, a student has taken the following notes:

- The Haudenosaunee Confederacy is a nearly 1,000-year-old alliance of six Native nations in the northeastern US.
- The members are bound by a centuries-old agreement known as the Great Law of Peace.
- Historian Bruce Johansen is one of several scholars who believe that the principles of the Great Law of Peace influenced the US Constitution.
- This theory is called the influence theory.
- Johansen cites the fact that Benjamin Franklin and Thomas Jefferson both studied the Haudenosaunee Confederacy.

The student wants to present the influence theory to an audience unfamiliar with the Haudenosaunee Confederacy. Which choice most effectively uses relevant information from the notes to accomplish this goal?

A) Historian Bruce Johansen believes that the Great Law of Peace was very influential.

B) The influence theory is supported by the fact that Benjamin Franklin and Thomas Jefferson both studied the Haudenosaunee Confederacy.

C) The influence theory holds that the principles of the Great Law of Peace, a centuries-old agreement binding six Native nations in the northeastern US, influenced the US Constitution.

D) Native people, including the members of the Haudenosaunee Confederacy, influenced the founding of the US in many different ways.

31

While researching a topic, a student has taken the following notes:

- In 1999, astronomer Todd Henry studied the differences in surface temperature between the Sun and nearby stars.
- His team mapped all stars within 10 parsecs (approximately 200 trillion miles) of the Sun.
- The surface temperature of the Sun is around 9,800°F, which classifies it as a G star.
- 327 of the 357 stars in the study were classified as K or M stars, with surface temperatures under 8,900°F (cooler than the Sun).
- 11 of the 357 stars in the study were classified as A or F stars, with surface temperatures greater than 10,300°F (hotter than the Sun).

The student wants to emphasize how hot the Sun is relative to nearby stars. Which choice most effectively uses relevant information from the notes to accomplish this goal?

A) At around 9,800°F, which classifies it as a G star, the Sun is hotter than most but not all of the stars within 10 parsecs of it.

B) Astronomer Todd Henry determined that the Sun, at around 9,800°F, is a G star, and several other stars within a 10-parsec range are A or F stars.

C) Of the 357 stars within ten parsecs of the Sun, 327 are classified as K or M stars, with surface temperatures under 8,900°F.

D) While most of the stars within 10 parsecs of the Sun are classified as K, M, A, or F stars, the Sun is classified as a G star due to its surface temperature of 9,800°F.

Unauthorized copying or reuse of any part of this page is illegal.

CONTINUE

32

While researching a topic, a student has taken the following notes:

- The *Atlantic Monthly* magazine was first published in 1857.
- The magazine focused on politics, art, and literature.
- In 2019, historian Cathryn Halverson published the book *Faraway Women and the "Atlantic Monthly."*
- Its subject is female authors whose autobiographies appeared in the magazine in the early 1900s.
- One of the authors discussed is Juanita Harrison.

The student wants to introduce Cathryn Halverson's book to an audience already familiar with the *Atlantic Monthly*. Which choice most effectively uses relevant information from the notes to accomplish this goal?

A) Cathryn Halverson's *Faraway Women and the "Atlantic Monthly"* discusses female authors whose autobiographies appeared in the magazine in the early 1900s.

B) A magazine called the *Atlantic Monthly*, referred to in Cathryn Halverson's book title, was first published in 1857.

C) *Faraway Women and the "Atlantic Monthly"* features contributors to the *Atlantic Monthly*, first published in 1857 as a magazine focusing on politics, art, and literature.

D) An author discussed by Cathryn Halverson is Juanita Harrison, whose autobiography appeared in the *Atlantic Monthly* in the early 1900s.

33

While researching a topic, a student has taken the following notes:

- The magnificent frigatebird (*fregata magnificens*) is a species of seabird that feeds mainly on fish, tuna, squid, and other small sea animals.
- It is unusual among seabirds in that it doesn't dive into the water for prey.
- One way it acquires food is by using its hook-tipped bill to snatch prey from the surface of the water.
- Another way it acquires food is by taking it from weaker birds by force.
- This behavior is known as kleptoparasitism.

The student wants to emphasize a similarity between the two ways a magnificent frigatebird acquires food. Which choice most effectively uses relevant information from the notes to accomplish this goal?

A) A magnificent frigatebird never dives into the water, instead using its hook-tipped bill to snatch prey from the surface.

B) Neither of a magnificent frigatebird's two ways of acquiring food requires the bird to dive into the water.

C) Of the magnificent frigatebird's two ways of acquiring food, only one is known as kleptoparasitism.

D) In addition to snatching prey from the water with its hook-tipped bill, a magnificent frigatebird takes food from other birds by force.

STOP

If you finish before time is called, you may check your work on this module only. Do not turn to any other module in the test.

Unauthorized copying or reuse of any part of this page is illegal.

No Test Material On This Page

Math

27 QUESTIONS

DIRECTIONS

The questions in this section address a number of important math skills.
Use of a calculator is permitted for all questions.

NOTES

Unless otherwise indicated:

- All variables and expressions represent real numbers.
- Figures provided are drawn to scale.
- All figures lie in a plane.
- The domain of a given function f is the set of all real numbers x for which $f(x)$ is a real number.

REFERENCE

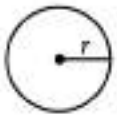

$A = \pi r^2$
$C = 2\pi r$

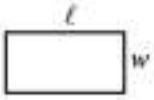

$A = \ell w$

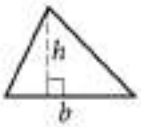

$A = \frac{1}{2}bh$

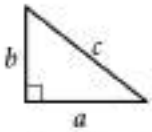

$c^2 = a^2 + b^2$

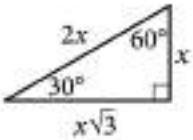

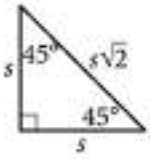

Special Right Triangles

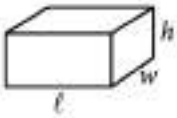

$V = \ell wh$

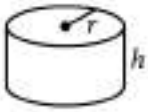

$V = \pi r^2 h$

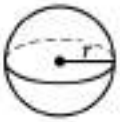

$V = \frac{4}{3}\pi r^3$

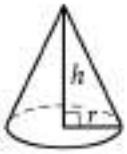

$V = \frac{1}{3}\pi r^2 h$

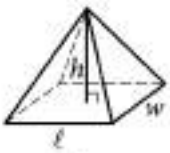

$V = \frac{1}{3}\ell wh$

The number of degrees of arc in a circle is 360.

The number of radians of arc in a circle is 2π.

The sum of the measures in degrees of the angles of a triangle is 180.

Unauthorized copying or reuse of any part of this page is illegal.

CONTINUE

For multiple-choice questions, solve each problem, choose the correct answer from the choices provided, and then circle your answer in this book. Circle only one answer for each question. If you change your mind, completely erase the circle. You will not get credit for questions with more than one answer circled, or for questions with no answers circled.

For student-produced response questions, solve each problem and write your answer next to or under the question in the test book as described below.

- Once you've written your answer, circle it clearly. You will not receive credit for anything written outside the circle, or for any questions with more than one circled answer.
- If you find **more than one correct answer**, write and circle only one answer.
- Your answer can be up to 5 characters for a **positive** answer and up to 6 characters (including the negative sign) for a **negative** answer, but no more.
- If your answer is a **fraction** that is too long (over 5 characters for positive, 6 characters for negative), write the decimal equivalent.
- If your answer is a **decimal** that is too long (over 5 characters for positive, 6 characters for negative), truncate it or round at the fourth digit.
- If your answer is a **mixed number** (such as $3\frac{1}{2}$), write it as an improper fraction (7/2) or its decimal equivalent (3.5).
- Don't include **symbols** such as a percent sign, comma, or dollar sign in your circled answer.

Unauthorized copying or reuse of any part of this page is illegal.

CONTINUE

1

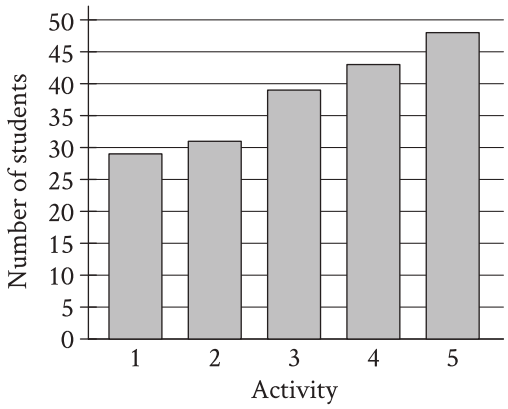

A group of students voted on five after-school activities. The bar graph shows the number of students who voted for each of the five activities. How many students chose activity 3?

A) 25

B) 39

C) 48

D) 50

2

What percentage of 300 is 75?

A) 25%

B) 50%

C) 75%

D) 225%

3

$$\frac{x^2}{25} = 36$$

What is a solution to the given equation?

A) 6

B) 30

C) 450

D) 900

4

3 more than 8 times a number x is equal to 83. Which equation represents this situation?

A) $(3)(8)x = 83$

B) $8x = 83 + 3$

C) $3x + 8 = 83$

D) $8x + 3 = 83$

Unauthorized copying or reuse of any part of this page is illegal.

CONTINUE

5

Hana deposited a fixed amount into her bank account each month. The function $f(t) = 100 + 25t$ gives the amount, in dollars, in Hana's bank account after t monthly deposits. What is the best interpretation of 25 in this context?

A) With each monthly deposit, the amount in Hana's bank account increased by $25.

B) Before Hana made any monthly deposits, the amount in her bank account was $25.

C) After 1 monthly deposit, the amount in Hana's bank account was $25.

D) Hana made a total of 25 monthly deposits.

6

A customer spent $27 to purchase oranges at $3 per pound. How many pounds of oranges did the customer purchase?

7

Nasir bought 9 storage bins that were each the same price. He used a coupon for $63 off the entire purchase. The cost for the entire purchase after using the coupon was $27. What was the original price, in dollars, for 1 storage bin?

8

x	$f(x)$
0	29
1	32
2	35

For the linear function f, the table shows three values of x and their corresponding values of $f(x)$. Which equation defines $f(x)$?

A) $f(x) = 3x + 29$

B) $f(x) = 29x + 32$

C) $f(x) = 35x + 29$

D) $f(x) = 32x + 35$

9

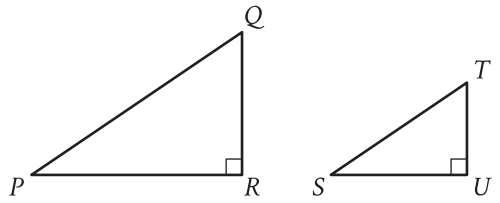

Note: Figures not drawn to scale.

Right triangles PQR and STU are similar, where P corresponds to S. If the measure of angle Q is 18°, what is the measure of angle S ?

A) 18°

B) 72°

C) 82°

D) 162°

Unauthorized copying or reuse of any part of this page is illegal.

CONTINUE

10

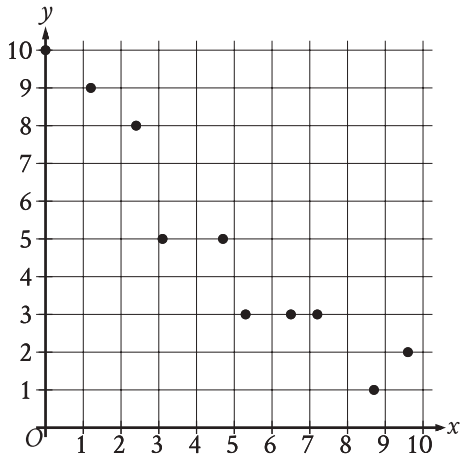

The scatterplot shows the relationship between two variables, x and y.

Which of the following equations is the most appropriate linear model for the data shown?

A) $y = 0.9 + 9.4x$

B) $y = 0.9 - 9.4x$

C) $y = 9.4 + 0.9x$

D) $y = 9.4 - 0.9x$

11

$$2.5b + 5r = 80$$

The given equation describes the relationship between the number of birds, b, and the number of reptiles, r, that can be cared for at a pet care business on a given day. If the business cares for 16 reptiles on a given day, how many birds can it care for on this day?

A) 0

B) 5

C) 40

D) 80

12

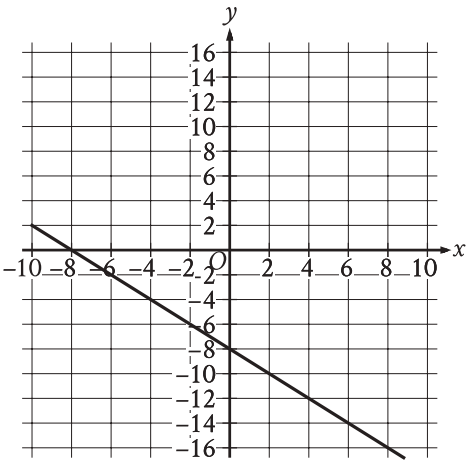

What is an equation of the graph shown?

A) $y = -2x - 8$

B) $y = x - 8$

C) $y = -x - 8$

D) $y = 2x - 8$

13

If $\frac{x}{8} = 5$, what is the value of $\frac{8}{x}$?

14

$$24x + y = 48$$
$$6x + y = 72$$

The solution to the given system of equations is (x, y). What is the value of y ?

Unauthorized copying or reuse of any part of this page is illegal.

CONTINUE

15

Line t in the xy-plane has a slope of $-\frac{1}{3}$ and passes through the point $(9, 10)$. Which equation defines line t ?

A) $y = 13x - \frac{1}{3}$

B) $y = 9x + 10$

C) $y = -\frac{x}{3} + 10$

D) $y = -\frac{x}{3} + 13$

16

The function $f(x) = 206(1.034)^x$ models the value, in dollars, of a certain bank account by the end of each year from 1957 through 1972, where x is the number of years after 1957. Which of the following is the best interpretation of "$f(5)$ is approximately equal to 243" in this context?

A) The value of the bank account is estimated to be approximately 5 dollars greater in 1962 than in 1957.

B) The value of the bank account is estimated to be approximately 243 dollars in 1962.

C) The value, in dollars, of the bank account is estimated to be approximately 5 times greater in 1962 than in 1957.

D) The value of the bank account is estimated to increase by approximately 243 dollars every 5 years between 1957 and 1972.

17

For a certain rectangular region, the ratio of its length to its width is 35 to 10. If the width of the rectangular region increases by 7 units, how must the length change to maintain this ratio?

A) It must decrease by 24.5 units.

B) It must increase by 24.5 units.

C) It must decrease by 7 units.

D) It must increase by 7 units.

18

Square P has a side length of x inches. Square Q has a perimeter that is 176 inches greater than the perimeter of square P. The function f gives the area of square Q, in square inches. Which of the following defines f ?

A) $f(x) = (x + 44)^2$

B) $f(x) = (x + 176)^2$

C) $f(x) = (176x + 44)^2$

D) $f(x) = (176x + 176)^2$

Unauthorized copying or reuse of any part of this page is illegal.

CONTINUE

19

$$\frac{14x}{7y} = 2\sqrt{w + 19}$$

The given equation relates the distinct positive real numbers w, x, and y. Which equation correctly expresses w in terms of x and y ?

A) $w = \sqrt{\frac{x}{y}} - 19$

B) $w = \sqrt{\frac{28x}{14y}} - 19$

C) $w = \left(\frac{x}{y}\right)^2 - 19$

D) $w = \left(\frac{28x}{14y}\right)^2 - 19$

20

Point O is the center of a circle. The measure of arc RS on this circle is 100°. What is the measure, in degrees, of its associated angle ROS ?

21

The expression $6\sqrt[5]{3^5x^{45}} \cdot \sqrt[8]{2^8x}$ is equivalent to ax^b, where a and b are positive constants and $x > 1$. What is the value of $a + b$?

22

A right triangle has sides of length $2\sqrt{2}$, $6\sqrt{2}$, and $\sqrt{80}$ units. What is the area of the triangle, in square units?

A) $8\sqrt{2} + \sqrt{80}$

B) 12

C) $24\sqrt{80}$

D) 24

23

The expression $4x^2 + bx - 45$, where b is a constant, can be rewritten as $(hx + k)(x + j)$, where h, k, and j are integer constants. Which of the following must be an integer?

A) $\frac{b}{h}$

B) $\frac{b}{k}$

C) $\frac{45}{h}$

D) $\frac{45}{k}$

Unauthorized copying or reuse of any part of this page is illegal.

CONTINUE

24

$$y = 2x^2 - 21x + 64$$
$$y = 3x + a$$

In the given system of equations, a is a constant. The graphs of the equations in the given system intersect at exactly one point, (x, y), in the xy-plane. What is the value of x ?

A) -8

B) -6

C) 6

D) 8

25

An isosceles right triangle has a hypotenuse of length 58 inches. What is the perimeter, in inches, of this triangle?

A) $29\sqrt{2}$

B) $58\sqrt{2}$

C) $58 + 58\sqrt{2}$

D) $58 + 116\sqrt{2}$

26

In the xy-plane, a parabola has vertex $(9, -14)$ and intersects the x-axis at two points. If the equation of the parabola is written in the form $y = ax^2 + bx + c$, where a, b, and c are constants, which of the following could be the value of $a + b + c$?

A) -23

B) -19

C) -14

D) -12

27

Function f is defined by $f(x) = -a^x + b$, where a and b are constants. In the xy-plane, the graph of $y = f(x) - 15$ has a y-intercept at $\left(0, -\frac{99}{7}\right)$. The product of a and b is $\frac{65}{7}$. What is the value of a?

STOP

If you finish before time is called, you may check your work on this module only. Do not turn to any other module in the test.

Unauthorized copying or reuse of any part of this page is illegal.

Math

27 QUESTIONS

DIRECTIONS

The questions in this section address a number of important math skills.
Use of a calculator is permitted for all questions.

NOTES

Unless otherwise indicated:

- All variables and expressions represent real numbers.
- Figures provided are drawn to scale.
- All figures lie in a plane.
- The domain of a given function f is the set of all real numbers x for which $f(x)$ is a real number.

REFERENCE

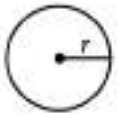

$A = \pi r^2$
$C = 2\pi r$

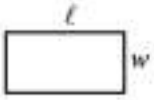

$A = \ell w$

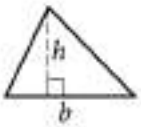

$A = \frac{1}{2}bh$

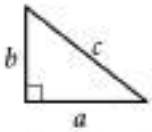

$c^2 = a^2 + b^2$

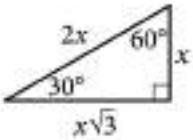

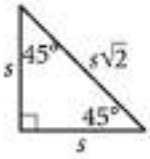

Special Right Triangles

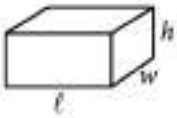

$V = \ell wh$

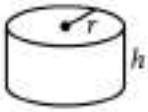

$V = \pi r^2 h$

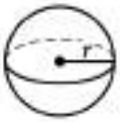

$V = \frac{4}{3}\pi r^3$

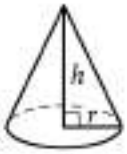

$V = \frac{1}{3}\pi r^2 h$

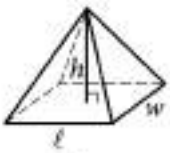

$V = \frac{1}{3}\ell wh$

The number of degrees of arc in a circle is 360.

The number of radians of arc in a circle is 2π.

The sum of the measures in degrees of the angles of a triangle is 180.

Unauthorized copying or reuse of any part of this page is illegal.

CONTINUE

For multiple-choice questions, solve each problem, choose the correct answer from the choices provided, and then circle your answer in this book. Circle only one answer for each question. If you change your mind, completely erase the circle. You will not get credit for questions with more than one answer circled, or for questions with no answers circled.

For student-produced response questions, solve each problem and write your answer next to or under the question in the test book as described below.

- Once you've written your answer, circle it clearly. You will not receive credit for anything written outside the circle, or for any questions with more than one circled answer.
- If you find **more than one correct answer**, write and circle only one answer.
- Your answer can be up to 5 characters for a **positive** answer and up to 6 characters (including the negative sign) for a **negative** answer, but no more.
- If your answer is a **fraction** that is too long (over 5 characters for positive, 6 characters for negative), write the decimal equivalent.
- If your answer is a **decimal** that is too long (over 5 characters for positive, 6 characters for negative), truncate it or round at the fourth digit.
- If your answer is a **mixed number** (such as $3\frac{1}{2}$), write it as an improper fraction (7/2) or its decimal equivalent (3.5).
- Don't include **symbols** such as a percent sign, comma, or dollar sign in your circled answer.

Unauthorized copying or reuse of any part of this page is illegal.

CONTINUE

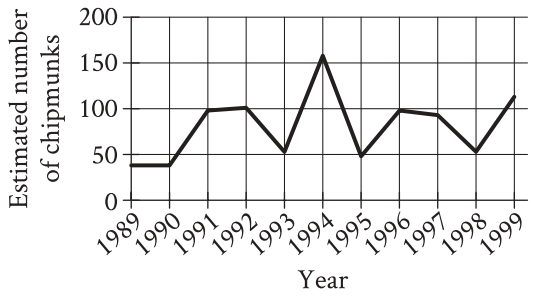

1

The line graph shows the estimated number of chipmunks in a state park on April 1 of each year from 1989 to 1999.

Based on the line graph, in which year was the estimated number of chipmunks in the state park the greatest?

A) 1989

B) 1994

C) 1995

D) 1998

2

A fish swam a distance of 5,104 yards. How far did the fish swim, in miles? (1 mile = 1,760 yards)

A) 0.3

B) 2.9

C) 3,344

D) 6,864

3

Which expression is equivalent to $12x^3 - 5x^3$?

A) $7x^6$

B) $17x^3$

C) $7x^3$

D) $17x^6$

4

$$x + y = 18$$
$$5y = x$$

What is the solution (x, y) to the given system of equations?

A) (15, 3)

B) (16, 2)

C) (17, 1)

D) (18, 0)

Unauthorized copying or reuse of any part of this page is illegal.

CONTINUE

5

The point $(8, 2)$ in the xy-plane is a solution to which of the following systems of inequalities?

A) $x > 0$
$y > 0$

B) $x > 0$
$y < 0$

C) $x < 0$
$y > 0$

D) $x < 0$
$y < 0$

6

$$|x - 5| = 10$$

What is one possible solution to the given equation?

7

$$f(x) = 7x + 1$$

The function gives the total number of people on a company retreat with x managers. What is the total number of people on a company retreat with 7 managers?

8

$$h(x) = x^2 - 3$$

Which table gives three values of x and their corresponding values of $h(x)$ for the given function h?

A)

x	1	2	3
$h(x)$	4	5	6

B)

x	1	2	3
$h(x)$	−2	1	6

C)

x	1	2	3
$h(x)$	−1	1	3

D)

x	1	2	3
$h(x)$	−2	1	3

9

The function f is defined by $f(x) = 270(0.1)^x$. What is the value of $f(0)$?

A) 0
B) 1
C) 27
D) 270

Unauthorized copying or reuse of any part of this page is illegal.

CONTINUE

10

To estimate the proportion of a population that has a certain characteristic, a random sample was selected from the population. Based on the sample, it is estimated that the proportion of the population that has the characteristic is 0.49, with an associated margin of error of 0.04. Based on this estimate and margin of error, which of the following is the most appropriate conclusion about the proportion of the population that has the characteristic?

A) It is plausible that the proportion is between 0.45 and 0.53.

B) It is plausible that the proportion is less than 0.45.

C) The proportion is exactly 0.49.

D) It is plausible that the proportion is greater than 0.53.

11

A moving truck can tow a trailer if the combined weight of the trailer and the boxes it contains is no more than 4,600 pounds. What is the maximum number of boxes this truck can tow in a trailer with a weight of 500 pounds if each box weighs 120 pounds?

A) 34

B) 35

C) 38

D) 39

12

$$-4x^2 - 7x = -36$$

What is the positive solution to the given equation?

A) $\frac{7}{4}$

B) $\frac{9}{4}$

C) 4

D) 7

13

The table summarizes the distribution of color and shape for 100 tiles of equal area.

	Red	Blue	Yellow	Total
Square	10	20	25	55
Pentagon	20	10	15	45
Total	30	30	40	100

If one of these tiles is selected at random, what is the probability of selecting a red tile? (Express your answer as a decimal or fraction, not as a percent.)

14

$$f(x) = 2x + 3$$

For the given function f, the graph of $y = f(x)$ in the xy-plane is parallel to line j. What is the slope of line j ?

Unauthorized copying or reuse of any part of this page is illegal.

CONTINUE

15

A proposal for a new library was included on an election ballot. A radio show stated that 3 times as many people voted in favor of the proposal as people who voted against it. A social media post reported that 15,000 more people voted in favor of the proposal than voted against it. Based on these data, how many people voted against the proposal?

A) 7,500
B) 15,000
C) 22,500
D) 45,000

16

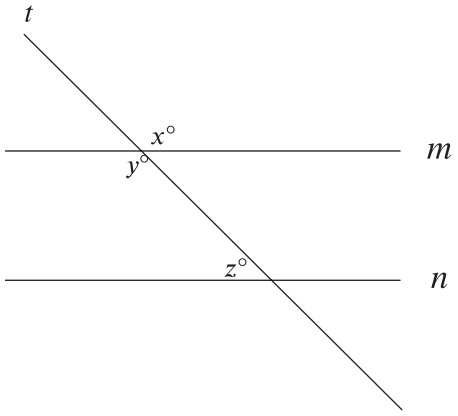

Note: Figure not drawn to scale.

In the figure, lines m and n are parallel. If $x = 6k + 13$ and $y = 8k - 29$, what is the value of z ?

A) 3
B) 21
C) 41
D) 139

17

$$-3x + 21px = 84$$

In the given equation, p is a constant. The equation has no solution. What is the value of p ?

A) 0
B) $\frac{1}{7}$
C) $\frac{4}{3}$
D) 4

18

$$f(x) = (x - 10)(x + 13)$$

The function f is defined by the given equation. For what value of x does $f(x)$ reach its minimum?

A) -130
B) -13
C) $-\frac{23}{2}$
D) $-\frac{3}{2}$

Unauthorized copying or reuse of any part of this page is illegal.

CONTINUE

19

The function $f(x) = \frac{1}{9}(x-7)^2 + 3$ gives a metal ball's height above the ground $f(x)$, in inches, x seconds after it started moving on a track, where $0 \le x \le 10$. Which of the following is the best interpretation of the vertex of the graph of $y = f(x)$ in the xy-plane?

A) The metal ball's minimum height was 3 inches above the ground.
B) The metal ball's minimum height was 7 inches above the ground.
C) The metal ball's height was 3 inches above the ground when it started moving.
D) The metal ball's height was 7 inches above the ground when it started moving.

20

In triangle JKL, $\cos(K) = \frac{24}{51}$ and angle J is a right angle. What is the value of $\cos(L)$?

21

$$-x^2 + bx - 676 = 0$$

In the given equation, b is a positive integer. The equation has no real solution. What is the greatest possible value of b ?

22

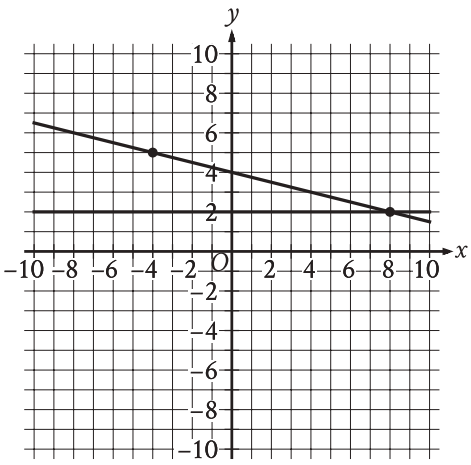

If a new graph of three linear equations is created using the system of equations shown and the equation $x + 4y = -16$, how many solutions (x, y) will the resulting system of three equations have?

A) Zero
B) Exactly one
C) Exactly two
D) Infinitely many

Unauthorized copying or reuse of any part of this page is illegal.

CONTINUE

23

$$f(x) = 5{,}470(0.64)^{\frac{x}{12}}$$

The function f gives the value, in dollars, of a certain piece of equipment after x months of use. If the value of the equipment decreases each year by p% of its value the preceding year, what is the value of p ?

A) 4

B) 5

C) 36

D) 64

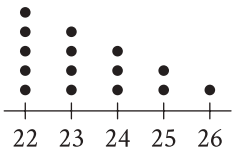

24

Data Set A

The dot plot represents the 15 values in data set A. Data set B is created by adding 56 to each of the values in data set A. Which of the following correctly compares the medians and the ranges of data sets A and B?

A) The median of data set B is equal to the median of data set A, and the range of data set B is equal to the range of data set A.

B) The median of data set B is equal to the median of data set A, and the range of data set B is greater than the range of data set A.

C) The median of data set B is greater than the median of data set A, and the range of data set B is equal to the range of data set A.

D) The median of data set B is greater than the median of data set A, and the range of data set B is greater than the range of data set A.

Unauthorized copying or reuse of any part of this page is illegal.

CONTINUE

25

The equation $x^2 + (y - 1)^2 = 49$ represents circle A. Circle B is obtained by shifting circle A down 2 units in the xy-plane. Which of the following equations represents circle B?

A) $(x - 2)^2 + (y - 1)^2 = 49$

B) $x^2 + (y - 3)^2 = 49$

C) $(x + 2)^2 + (y - 1)^2 = 49$

D) $x^2 + (y + 1)^2 = 49$

26

Two identical rectangular prisms each have a height of 90 centimeters (cm). The base of each prism is a square, and the surface area of each prism is K cm^2. If the prisms are glued together along a square base, the resulting prism has a surface area of $\frac{92}{47}K$ cm^2. What is the side length, in cm, of each square base?

A) 4

B) 8

C) 9

D) 16

27

210 is p% greater than 30. What is the value of p ?

STOP

If you finish before time is called, you may check your work on this module only. Do not turn to any other module in the test.

Unauthorized copying or reuse of any part of this page is illegal.

No Test Material On This Page

No Test Material On This Page

No Test Material On This Page

No Test Material On This Page

No Test Material On This Page

No Test Material On This Page

No Test Material On This Page

The SAT®

GENERAL DIRECTIONS

- You may work on only one module at a time.
- If you finish a module before time is called, check your work on that module only. You may NOT turn to any other module.

MARKING YOUR ANSWERS

- Be sure to answer your questions properly in this book.
- Circle only one answer to each question. If you change your mind, completely erase the circle. You will not get credit for questions with more than one answer circled, or for questions with no answers circled.

USING YOUR TEST BOOK

- You may use the test book for scratch work.
- You may not fold or remove pages or portions of a page from this book, or take the book from the testing room.

© 2022 College Board. College Board, SAT, and the acorn logo are registered trademarks of College Board.

WF2P0019

The SAT®

Practice Test #4

ANSWER EXPLANATIONS

These answer explanations are for students taking the digital SAT in nondigital format.

CollegeBoard SAT®

© 2022 College Board. College Board, SAT, and the acorn logo are registered trademarks of College Board.

Reading and Writing

Module 1

(33 questions)

QUESTION 1

Choice B is the best answer because it most logically completes the text's discussion of the OSIRIS-REx spacecraft's contact with the asteroid 101955 Bennu. In this context, "collected" means acquired and took away. The text indicates that although the boulders on the asteroid's surface caused some unforeseen problems, OSIRIS-REx was able to gather a sample to return to Earth. This context suggests that OSIRIS-REx successfully collected a sample of 101955 Bennu.

Choice A is incorrect because in this context "attached" means connected or affixed. The text indicates that OSIRIS-REx gathered pieces of 101955 Bennu to bring to Earth; it doesn't suggest that the spacecraft attached anything to the asteroid. *Choice C* is incorrect because in this context "followed" means tracked or traveled behind and the text discusses OSIRIS-REx's brief encounter with 101955 Bennu during which the spacecraft gathered a sample to bring to Earth. The text doesn't suggest that the spacecraft tracked the sample, and it's not clear what it would mean for the spacecraft to travel behind the sample it collected. *Choice D* is incorrect because in this context "replaced" means put back or returned. The text indicates that OSIRIS-REx gathered pieces of 101955 Bennu to bring to Earth but doesn't suggest that anything was returned to the asteroid.

QUESTION 2

Choice A is the best answer because it most logically completes the text's discussion of the Moon's surface. In this context, "reflect" means show or make apparent. The text states that because the surface of the Moon was softer when the Moon was still forming than it is now, early asteroid and meteoroid impacts "would have left less of an impression" and, as a result, evidence of them may no longer exist. This context supports the idea that the surface of the Moon may not accurately show signs of early impact events.

Choice B is incorrect because it wouldn't make sense to say that the surface of the Moon may not accurately "receive," or acquire or experience, early impacts from asteroids or meteoroids. The text indicates that the impacts have already occurred, and it isn't clear how the Moon's surface could be accurate or inaccurate in experiencing them. *Choice C* is incorrect because it wouldn't make sense to say that the surface of the Moon may not accurately "evaluate," or determine the significance or condition of, early impacts from asteroids or meteoroids, since that would suggest that it's possible for the Moon's surface to make a decision of any kind. *Choice D* is incorrect. In this context, "mimic" would mean to deliberately simulate or closely imitate something. It wouldn't make sense to say that the surface of the Moon may not accurately mimic early asteroid and meteoroid impacts, since that would suggest that it's possible for the Moon to deliberately imitate something.

QUESTION 3

Choice A is the best answer because it most logically completes the text's discussion about handedness in animals. As used in this context, "recognizable" means apparent or identifiable. The text indicates that handedness is "easy to observe in humans," but that animal-behavior researchers use special tasks to determine handedness in other animals. This context and the use of "less" before the blank indicate that compared with handedness in humans, handedness in other animals is less recognizable.

Choice B is incorrect because there's nothing in the text to suggest that handedness is less "intriguing," or fascinating, in nonhuman animals than it is in humans. The text focuses on how easy it is to observe handedness in humans as compared with other animals; the text doesn't suggest that handedness is more fascinating in humans. *Choice C* is incorrect because there's nothing in the text to suggest that handedness is less "significant," or important or meaningful, in nonhuman animals than it is in humans. The text focuses on how easy it is to observe handedness in humans as compared with other animals; the text doesn't suggest that handedness is more significant in humans. *Choice D* is incorrect because "useful," or functional or helpful, wouldn't make sense in context. The text focuses on the ease with which researchers can determine whether an animal or person is right- or left-handed, not on how useful handedness in nonhuman animals is compared with handedness in humans.

QUESTION 4

Choice C is the best answer because it most logically completes the text's discussion of the influences on Banisadr's work. As used in this context, "unimportant" means trivial or lacking value. "It is by no means" establishes that the word that goes in the blank is contradicted by other information; the material that follows "indeed" later in that sentence provides the contradicting information—namely, that Banisadr himself cites Bosch as an inspiration. In other words, the sentence indicates that Bosch's influence on Banisadr is significant, and thus recognizing that influence is by no means unimportant.

Choice A is incorrect because it wouldn't make sense to say that recognizing Bosch's influence on Banisadr isn't "substantial," or meaningful. The text states that Banisadr himself cites Bosch as an influence. *Choice B* is incorrect because it wouldn't make sense to say that it isn't "satisfying," or pleasing, to recognize Bosch's influence on Banisadr. The text states that Banisadr himself cites Bosch as an influence. *Choice D* is incorrect because it wouldn't make sense to say that recognizing Bosch's influence on Banisadr isn't "appropriate," or suitable. The text indicates that Banisadr himself notes that Bosch's work has had an effect on him.

QUESTION 5

Choice A is the best answer because it most accurately describes the main purpose of the text. The text begins by stating that the new picture "failed to fit in" with the other items that the shop owner has. The text goes on to illustrate that point by describing the other pictures the shop owner has, indicating that the shop owner is fuming because he doesn't think the new picture belongs in the store. In the second paragraph, however, the text indicates that the shop owner is "secretly proud of his acquisition." The main purpose of the text is thus to reveal the shop owner's conflicted feelings about the new picture.

Choice B is incorrect because the text doesn't suggest that the shop owner resents the young man who sold him the new picture; in fact, the text gives no indication of the owner's feelings about the young man at all. *Choice C* is incorrect. Although the text indicates that the new picture is different from the other items in the shop, there's no suggestion that the shop owner prizes either the new picture or the pictures of the city, pets, and landscapes more than he prizes any other items. *Choice D* is incorrect because the text doesn't describe what the new picture looks like; rather, the text identifies some of the other kinds of images that the shop owner has and states that they're different from the new picture without explaining how they're different.

QUESTION 6

Choice B is the best answer because it most accurately describes the overall structure of the text. First, the speaker describes observing a "most beautiful" sight: a tree ("black cypress") standing out from the golden sky behind it, looking like a person's finger "pointing upwards" and appearing "sensitive" and "exquisite." Then the speaker wonders about the image's meaning, asking why the finger is black and why it's pointing upward. Thus, the text moves from the speaker's description of a distinctive sight in nature to her pondering about what meaning to attribute to that sight.

Choice A is incorrect because the speaker assesses a natural sight—a "black cypress" tree standing "against a gold, gold sky" like a pointed finger—but doesn't question the accuracy of her own assessment. Although she wonders why the finger, which is really a tree, is black and why it's pointing, the speaker doesn't suggest that her belief that the tree resembles a finger is wrong. *Choice C* is incorrect. Although the speaker describes seeing a "black cypress" tree standing "against a gold, gold sky" like a pointed finger, she wonders about that natural image (asking why the finger, which is really a tree, is black and why it's pointing) and doesn't give any indication that any people are present in the scene. *Choice D* is incorrect. Although the speaker examines and wonders about one thing in her surroundings—a "black cypress" tree standing "against a gold, gold sky" like a pointed finger—she doesn't address her own emotional state or consider how it's affected by her surroundings.

QUESTION 7

Choice D is the best answer because it best describes the overall structure of the text. The speaker begins by stating that he has heard that others are accusing him of seeking to destroy institutions. The speaker then addresses this criticism by stating that he is "neither for nor against institutions." Instead, the speaker states that his ultimate goal is to instill "the institution of the dear love of comrades" everywhere in the country. Therefore, the overall structure of the text is best described as an address of criticism followed by an announcement of a grand ambition.

Choice A is incorrect. While the speaker does address an opinion of him that he believes to be untrue, he doesn't indicate that this attitude has become increasingly prevalent. The speaker also concludes by explaining his goal for the future rather than his current worldview. *Choice B* is incorrect because the text doesn't portray the speaker as isolated or regretful, and the speaker gestures toward a hope for societal change but doesn't offer an explicit prediction that it will happen. *Choice C* is incorrect because the speaker addresses a criticism of him that he believes to be false; he doesn't admit any personal shortcomings. Moreover, the speaker concludes by stating a goal he has rather than showcasing his achievements.

QUESTION 8

Choice B is the best answer because it most accurately describes the function of the third sentence within the overall structure of the text. The third sentence makes a generalization, asserting that evolutionary links between predators and prey can persist across great expanses of time and distance. This generalization is exemplified by the text's discussion of the relationship between mimosa trees and *B. terrenus* beetles. When mimosa trees were introduced to North America in 1785, no *B. terrenus* beetles were present, so the relationship between the trees and the beetles that exists in their native East Asia was disrupted. When the beetles were introduced to North America more than 200 years later, however, they quickly attacked mimosa trees, illustrating the generalization that links between predators and prey "can persist across centuries and continents."

Choice A is incorrect because the third sentence doesn't indicate that Chang and colleagues were investigating any particular hypothesis. According to the text, Chang and colleagues were simply monitoring mimosa trees when the beetles happened to be introduced to the area. *Choice C* is incorrect because the third sentence offers a generalization about the relationship between predators and prey, not an explanation for the findings of Chang and colleagues that differs from an explanation presented elsewhere in the text. *Choice D* is incorrect because the third sentence doesn't discuss any particular species (either the species mentioned elsewhere in the text or any other) and doesn't help explain why species spread to new locations.

QUESTION 9

Choice B is the best answer because it describes the most likely way that Graeber and Wengrow (Text 2) would respond to the "conventional wisdom" presented in Text 1. According to Text 1, the conventional wisdom about human social systems is that they developed through stages, beginning with hunter-gatherer bands, then moving to clan associations, then chiefdoms, and finally arriving at states with bureaucratic structures. Text 2 indicates that Graeber and Wengrow believe that human social systems have been flexible, shifting between different types of structures, including both hierarchical and collective systems, and that these shifts may have even occurred seasonally. This suggests that Graeber and Wengrow would dispute the idea that developments in social structures have followed a linear progression through distinct stages.

Choice A is incorrect because nothing in Text 2 suggests that Graeber and Wengrow believe that decentralized collective societies are more significant than hierarchical systems. Text 2 is focused on Graeber and Wengrow's view that humans have flexibly shifted among various social structures, not on the importance of particular structures relative to others. *Choice C* is incorrect because Text 2 doesn't include any information suggesting that Graeber and Wengrow believe that hierarchies didn't emerge until after the rise of agriculture. In fact, Text 2 indicates that Graeber and Wengrow cite evidence suggesting that some hunter-gatherer groups formed social structures with hierarchical elements ("communities that included esteemed individuals") 50,000 years ago, long before the rise of agriculture, which Text 1 says occurred around 12,000 years ago.

Choice D is incorrect because there's no information in Text 2 suggesting that Graeber and Wengrow would challenge the assumption that groupings of hunter-gatherers were among the earliest forms of social structure. Although Text 1 does indicate that hunter-gatherer groups are assumed to be the earliest human social system, Text 2 says only that Graeber and Wengrow believe that some hunter-gatherer groups made use of different social structures at different times. Text 2 doesn't imply that Graeber and Wengrow doubt that hunter-gatherer groups preceded most other social structures.

QUESTION 10

Choice D is the best answer because it most accurately states the main idea of the text. The text describes Mary's activities in an overgrown hidden garden, saying that she was "very much absorbed" and was "only becoming more pleased with her work every hour" rather than getting tired of it. She also thinks of garden activities as a "fascinating sort of play." Thus, the main idea of the text is that Mary feels very satisfied when taking care of the garden.

Choice A is incorrect because the text never makes any mention of Mary's chores. *Choice B* is incorrect because the text indicates that Mary finds pulling up weeds to be fascinating, not boring. *Choice C* is incorrect because Mary thinks of garden activities in and of themselves as play, not as something necessary to do to create a space to play.

QUESTION 11

Choice C is the best answer because it presents a description of how the human mind is like a flower that is directly supported by the text. The text compares the needs of a "fragile and lovely flower" to those of the speaker's "tender mind": both need to be fed if they're going to survive. Without such feeding, they'll "beginneth straightway to languish," or weaken. Thus, the text suggests that the human mind is like a flower in that they both need proper nourishment in order to thrive.

Choice A is incorrect because the text doesn't address the passage of time or describe either the human mind or a flower as becoming increasingly vigorous. *Choice B* is incorrect because the text doesn't suggest that human minds or flowers draw strength from changes in weather. The references to rain in the text pertain to a flower's need for water rather than the general effects of changing weather. *Choice D* is incorrect because the text doesn't suggest that the human mind or a flower will persist regardless of challenging circumstances. In fact, the text indicates that they'll both languish right away if not given what they need.

QUESTION 12

Choice D is the best answer because it most accurately states the main idea of the text. After establishing that Buck views most people "as nothing," the text explains that Buck won't acknowledge people other than Thornton unless they appear friendly toward Thornton, and even then he's only reluctantly accepting. Thus, the text focuses on the idea that Thornton has a special status in Buck's mind, with Buck holding him in higher regard than other people.

Choice A is incorrect because the text conveys that Buck isn't social with people other than Thornton but doesn't address Buck's life or temperament before he lived with Thornton. *Choice B* is incorrect because the text conveys that Buck doesn't really care about people other than Thornton and is aloof toward them. However, there's no indication that Buck mistrusts and avoids people generally; indeed, he accepts Thornton, who is a human. *Choice C* is incorrect because the text refers to random travelers praising and petting Buck and Thornton's partners giving Buck favors, but there's no indication that any of these people are Thornton's friends or that they have a particular fondness for Buck.

QUESTION 13

Choice A is the best answer because it uses data from the graph to accurately complete the text. The graph shows the number of organic farms located in each of six US states in 2016: between 2,600 and 2,800 in California; between 1,200 and 1,400 in Wisconsin; between 1,000 and 1,200 in New York; approximately 800 in Pennsylvania; and between 600 and 800 in both Iowa and Washington. The last sentence of the text provides information about the number of organic farms in 2016, first describing the number in California. The best completion of the sentence is the choice that accurately describes the number of organic farms in 2016 in another state, which the assertion that Washington had between 600 and 800 organic farms provides.

Choice B is incorrect because it doesn't accurately reflect the data from the graph. The graph indicates that there were between 1,000 and 1,200 organic farms in New York, not fewer than 800 organic farms. *Choice C* is incorrect because it doesn't accurately reflect the data from the graph. While the graph indicates that there were between 1,200 and 1,400 organic farms in Wisconsin in 2016, there were only between 600 and 800 in Iowa. *Choice D* is incorrect because it doesn't accurately reflect the data from the graph. The graph indicates that in 2016 there were approximately 800 organic farms in Pennsylvania, not more than 1,200.

QUESTION 14

Choice B is the best answer because it presents a finding that, if true, would most directly support Gómez-Bahamón and her team's hypothesis about fork-tailed flycatchers. The text indicates that although two subspecies of the birds live in the same region, the tail feathers of the migrating males make a higher-pitched sound than the tail feathers of the nonmigrating males do. Gómez-Bahamón and her team hypothesize that female fork-tailed flycatchers are attracted to the particular sound made by the tail feathers of males of their own subspecies, which will bring about additional "genetic and anatomical divergence" between the two subspecies. If it were found that the pitch generated by the tail feathers of migrating males is getting higher over successive generations, it would indicate that the shape of the migrating subspecies' tail feathers is diverging further from that of the nonmigrating subspecies. And if females continue to prefer the sounds of the males of their own subspecies, the females of the migrating subspecies will become acclimated to increasingly higher pitches over subsequent generations, causing further divergence between the subspecies. Thus, if it were found that migrating males' tail feathers were producing higher pitches over time, that would support the researchers' hypothesis.

Choice A is incorrect because the researchers' hypothesis is that female flycatchers prefer the sounds produced by the tail feathers of males of their own subspecies, which will lead to further divergence between the two subspecies. This finding is about the shape of wing feathers and how that affects long-distance flight, whereas the hypothesis is about the shape of tail feathers and how that relates to female mate preference. *Choice C* is incorrect because the researchers' hypothesis is that female flycatchers prefer the sounds produced by the tail feathers of males of their own subspecies, which will lead to further divergence between the two subspecies. This finding focuses on how the tail feather sounds communicate different messages, which doesn't address differences between the subspecies or female preferences. *Choice D* is incorrect because the researchers' hypothesis is that female flycatchers prefer the sounds produced by the tail feathers of males of their own subspecies, which will lead to further divergence between the two subspecies. The finding that breeding habits haven't changed for either subspecies does not, by itself, suggest anything about female preferences or divergence between the two subspecies.

QUESTION 15

Choice C is the best answer because it most effectively completes the example regarding the ablation rate of iron. The table shows the ablation rates for three elements—iron, potassium, and sodium—found in cosmic dust that comes from one of four sources. The text says that the ablation rate for a given element in slower-moving SPC or AST dust was lower than the ablation rate for that same element in faster-moving HTC or OCC dust. The text then presents the first part of an example of this pattern, describing an ablation rate of 28% for iron in AST dust. The information that iron from HTC dust had an ablation rate of 90% is therefore the most effective way to complete this example—the comparison of a relatively low ablation rate for iron in slower-moving AST dust with a relatively high ablation rate for iron in faster-moving HTC dust illustrates the tendency of ablation rates for a given element to be lower in slower-moving dust than in faster-moving dust.

Choice A is incorrect because the text indicates that SPC dust, like AST dust, moves relatively slowly; a comparison of the ablation rates of iron from two slower-moving dust sources could not be an example of the difference between ablation rates in slower-moving dust and faster-moving dust, which is the pattern that the example is supposed to illustrate. *Choice B* is incorrect because the example in the text is supposed to illustrate the difference in the ablation rates of the same element from slower-moving dust and faster-moving dust, and the first part of the example provides data about the ablation rate of iron, which means the second part of the example must also be about the ablation rate of iron, not the ablation rate of sodium. *Choice D* is incorrect because the example in the text is supposed to illustrate the difference in the ablation rates of the same element from slower-moving dust and faster-moving dust, and the first part of the example provides data about the ablation rate of iron, which means the second part of the example must also be about the ablation rate of iron, not the ablation rate of sodium. Additionally, any ablation rate from AST dust would be ineffective in this example since AST dust is referenced in the first part of the example and thus additional data focused on AST dust would not illustrate a variation across dust types.

QUESTION 16

Choice A is the best answer because it presents the quotation that best illustrates the journalist's claim. By indicating that a collective didn't continue because it was hard to share credit and responsibilities within the group even though the company was enjoyable, the quotation shows that working collaboratively can be difficult for artists who are used to having complete control over their work.

Choice B is incorrect because the quotation indicates that members of a collective are able to collaborate together and have agreed on a fair way to manage their responsibilities; this doesn't demonstrate the challenge of sharing control among members of a collective. *Choice C* is incorrect because the quotation highlights the support and encouragement of individual expression an artist experiences due to working in a collective; these positive aspects don't demonstrate the challenge of sharing control among members of a collective. *Choice D* is incorrect because the quotation doesn't address any challenges of sharing control among members of a collective; it simply indicates that artists sometimes choose to work with collectives without having to be a member. Therefore, the quotation doesn't illustrate the journalist's claim.

QUESTION 17

Choice A is the best answer because it most effectively uses data from the table to complete the statement. The text explains that mycorrhizal hosts are plants that benefit from the presence of mycorrhizal fungi in the soil and that some such plants produce more mass when grown in the presence of these fungi, while for nonmycorrhizal species the fungi either have no effect or may be harmful. The experiment included two mycorrhizal hosts (corn and marigold) and one nonmycorrhizal species (broccoli). Given the claim in the text that nonmycorrhizal species will see either no difference or a decrease in mass when exposed to mycorrhizal fungi, the student would likely have been surprised by the higher average mass for broccoli grown in the presence of the fungi than the broccoli grown in the soil treated to kill fungi.

Choice B is incorrect. Although this choice accurately describes the corn data from the table, the fact that the mycorrhizal host corn is more massive in the presence of the fungi likely fits with what the student expected and would therefore not be surprising. *Choice C* is incorrect. Although this choice accurately describes the marigold data from the table, the fact that the mycorrhizal host marigold is more massive in the presence of the fungi is likely what the student expected and thus would not be surprising. *Choice D* is incorrect because it does not accurately represent the data in the table—when grown in soil treated to kill fungi, corn had an average mass of 3.8 g while broccoli had an average mass of 7g—and because making comparisons among the plants in the no-fungi condition, by itself, does not provide a basis to compare the average mass of mycorrhizal hosts and nonmycorrhizal species grown in the presence of the fungi with those grown in the soil treated to kill fungi.

QUESTION 18

Choice A is the best answer because it presents the conclusion that most logically completes the text's discussion about the significance of the cupid found at Pompeii. The text indicates that the cupid is near a statue of a female figure who is fishing, and it goes on to indicate that because Venus is associated with cupids, some scholars believe the female figure to be the goddess Venus. But the text then says that, according to archaeologist Carla Brain, cupids may have also been associated with the activity of fishing, which, if true, would suggest that the mere appearance of a cupid near a female figure engaged in fishing does not indicate with certainty that the figure is Venus (that is, the cupid might be associated with fishing, and the figure might be anyone at all).

Choice B is incorrect because the text says nothing about how often Venus was depicted fishing in Roman art: it only implies that in certain instances a female figure may or may not be Venus. *Choice C* is incorrect because Carla Brain's proposed explanation for the presence of the cupids makes no reference to the female figure, and so the possibility that the figure in the artworks is in fact Venus cannot be definitively eliminated. *Choice D* is incorrect because there is nothing in the text to suggest that the only reasonable way to interpret the figure is as Venus.

QUESTION 19

Choice A is the best answer. The convention being tested is the use of plural and possessive nouns. The plural possessive noun "people's" and the plural noun "stories" correctly indicate that there are multiple stories from multiple people.

Choice B is incorrect because the context requires the plural possessive noun "people's" and the plural noun "stories," not the plural noun "peoples" and the singular possessive noun "story's." *Choice C* is incorrect because the context requires the plural possessive noun "people's," not the plural noun "peoples." *Choice D* is incorrect because the context requires the plural noun "stories," not the singular possessive noun "story's."

QUESTION 20

Choice D is the best answer. The convention being tested is the use of verbs to express tense. In this choice, the present tense verb "survives" correctly indicates that the wood frog regularly survives subfreezing temperatures by producing large amounts of glucose.

Choice A is incorrect because the past perfect verb "had survived" doesn't indicate that the wood frog regularly survives subfreezing temperatures by producing large amounts of glucose. *Choice B* is incorrect because the past tense verb "survived" doesn't indicate that the wood frog regularly survives subfreezing temperatures by producing large amounts of glucose. *Choice C* is incorrect because the conditional verb "would survive" doesn't indicate that the wood frog regularly survives subfreezing temperatures by producing large amounts of glucose.

QUESTION 21

Choice D is the best answer. The convention being tested is punctuation use between sentences. In this choice, the period is used correctly to mark the boundary between one sentence ("Defying…fast") and another sentence that begins with a supplementary phrase ("During…Olympics").

Choice A is incorrect. When a dash is present in a sentence ("ran—fast"), it's not conventional to use another dash ("fast—during") to mark the boundary between sentences because it creates a potentially confusing sentence. In this context, a period, semicolon, or colon would be clear and more conventional. *Choice B* is incorrect because it results in a run-on sentence. The sentences ("Defying…fast") and ("during…Olympics") are fused without punctuation and/or a conjunction. *Choice C* is incorrect because it results in a comma splice. A comma can't be used in this way to mark the boundary between sentences.

QUESTION 22

Choice D is the best answer. The convention being tested is subject-verb agreement. The singular verb "is" agrees in number with the singular subject "the triangle."

Choice A is incorrect because the plural verb "are" doesn't agree in number with the singular subject "the triangle." *Choice B* is incorrect because the plural verb "have been" doesn't agree in number with the singular subject "the triangle." *Choice C* is incorrect because the plural verb "were" doesn't agree in number with the singular subject "the triangle."

QUESTION 23

Choice B is the best answer. The convention being tested is the coordination of main clauses within a sentence. This choice uses a semicolon in a conventional way to join the first main clause ("In 2004…sampler") and the second main clause ("in 2014…pillars").

Choice A is incorrect because it results in a comma splice. Without a conjunction following it, a comma can't be used in this way to join two main clauses. The word "later" is an adverb and cannot be used to join two main clauses unless it is preceded by a conjunction. *Choice C* is incorrect because it results in a comma splice. Without a conjunction following it, a comma can't be used in this way to join two main clauses. *Choice D* is incorrect because it results in a comma splice. Without a conjunction following it, a comma can't be used in this way to join two main clauses. The word "later" is an adverb and cannot be used to join two main clauses unless it is preceded by a conjunction.

QUESTION 24

Choice C is the best answer. The convention being tested is subject-modifier placement. This choice makes the noun phrase "Julian's 1935 synthesis" the subject of the sentence and places it immediately after the modifying phrase "named…years." In doing so, this choice clearly establishes that Julian's 1935 synthesis of the alkaloid physostigmine—and not another noun in the sentence—was named in 1999 as one of the greatest achievements by a US chemist in the past hundred years.

Choice A is incorrect because it results in a dangling modifier. The placement of the noun "Julian" immediately after the modifying phrase illogically suggests that Julian himself was named as one of the greatest achievements by a US chemist in the past hundred years. *Choice B* is incorrect because it results in a dangling modifier. The placement of the prepositional phrase "in 1935" immediately after the modifying phrase illogically and confusingly suggests that "in 1935" was named as one of the greatest achievements by a US chemist in the past hundred years. *Choice D* is incorrect because it results in a dangling modifier. The placement of the noun phrase "the alkaloid physostigmine" immediately after the modifying phrase illogically and confusingly suggests that the alkaloid physostigmine itself (not the synthesis of it) was named as one of the greatest achievements by a US chemist in the past hundred years.

QUESTION 25

Choice B is the best answer. The convention being tested is the punctuation of items in a complex series (a series including internal punctuation). The semicolon after "nonnative" is correctly used to separate the first item ("growing diverse plant species, both native and nonnative") and the second item ("fostering scientific research") in the series of things that botanical gardens are dedicated to. Further, the comma after "species" is correctly used to separate the noun phrase "diverse plant species" and the supplementary phrase "both native and nonnative" that modifies it.

Choice A is incorrect because a comma (specifically, the comma after "nonnative") can't be used in this way to separate items in a complex series. *Choice C* is incorrect because a semicolon can't be used in this way to separate the noun phrase "diverse plant species" and the supplementary phrase "both native and nonnative" that modifies it. Further, a comma can't be used in this way to separate items in a complex series. *Choice D* is incorrect because it fails to use appropriate punctuation to separate the noun phrase "diverse plant species" and the supplementary phrase "both native and nonnative" that modifies it. Further, a comma can't be used in this way to separate items in a complex series.

QUESTION 26

Choice A is the best answer. The convention being tested is the punctuation of a supplementary word or phrase between two main clauses. This choice correctly uses a comma to separate the supplementary adverb "however" from the preceding main clause ("Okinaka doesn't…single-handedly") and a semicolon to join the next main clause ("all…culture") to the rest of the sentence. Further, placing the semicolon after "however" correctly indicates that the information in the preceding main clause (Okinaka doesn't make such decisions single-handedly) is contrary to what might be assumed from the information in the previous sentence (Okinaka sits on the review board that adds new sites to the Hawaii Register of Historic Places).

Choice B is incorrect because placing the semicolon after "single-handedly" and the comma after "however" illogically indicates that the information in the next main clause (all historical designations must be approved by a group of experts) is contrary to the information in the previous clause (Okinaka doesn't make such decisions single-handedly). *Choice C* is incorrect because it results in a comma splice. Commas can't be used in this way to punctuate a supplementary word or phrase between two main clauses. *Choice D* is incorrect because it results in a run-on sentence. The two main clauses are fused without punctuation and/or a conjunction.

QUESTION 27

Choice C is the best answer. "Finally" logically signals that the bill passing—following many attempts between 1968 and 1983—is the final, concluding event in the sequence described in the previous sentences.

Choice A is incorrect because "instead" illogically signals that the bill passing is an alternative to one of the events described in the previous sentences. It is the final event in the sequence. *Choice B* is incorrect because "likewise" illogically signals that the bill passing is similar to one of the events described in the previous sentences. Instead, it is the final event in the sequence. *Choice D* is incorrect because "additionally" illogically signals that the bill passing is merely another event described along with the events of the previous sentences. Instead, it is the final, concluding event in the sequence.

QUESTION 28

Choice D is the best answer. "However" logically signals that this sentence, which indicates that the Pūhāhonu volcano may be larger than the Mauna Loa volcano, offers a contrast to or refutation of the previous assumption that Mauna Loa is the largest shield volcano.

Choice A is incorrect because "secondly" illogically signals that this sentence merely offers an additional or secondary point concerning the previous assumption that Mauna Loa is the largest shield volcano. Instead, the sentence offers a contrast to or refutation of that assumption. *Choice B* is incorrect because "consequently" illogically signals that this sentence offers a result or consequence of the previous assumption that Mauna Loa is the largest shield volcano. Instead, the sentence offers a contrast to or refutation of that assumption. *Choice C* is incorrect because "moreover" illogically signals that this sentence merely adds to the previous

assumption that Mauna Loa is the largest shield volcano. Instead, the sentence offers a contrast to or refutation of that assumption.

QUESTION 29

Choice A is the best answer. "In addition" logically signals that the detail in this sentence—that Coleridge-Taylor included traditional African music in his classical compositions—adds to the information in the previous sentence. Specifically, the previous sentence indicates one way in which Coleridge-Taylor emphasized his mixed-race ancestry, and the claim that follows indicates a second, additional way.

Choice B is incorrect because "actually" illogically signals that the detail in this sentence is surprising in light of the information in the previous sentence. Instead, the detail adds to the information, indicating a second, additional way in which Coleridge-Taylor emphasized his mixed-race ancestry. *Choice C* is incorrect because "however" illogically signals that the detail in this sentence contrasts with the information in the previous sentence. Instead, the detail adds to the information, indicating a second, additional way in which Coleridge-Taylor emphasized his mixed-race ancestry. *Choice D* is incorrect because "regardless" illogically signals that the detail in this sentence is true despite the information in the previous sentence. Instead, the detail adds to the information, indicating a second, additional way in which Coleridge-Taylor emphasized his mixed-race ancestry.

QUESTION 30

Choice A is the best answer. "Therefore" logically signals that the action described in this sentence—the researchers theorizing that the dish was named for its effect on diners—is a result or consequence of the previous observation that the dish had a calming effect.

Choice B is incorrect because "alternately" illogically signals that the action described in this sentence offers an alternative or contrast to the previous observation that the dish had a calming effect. Instead, the action is a result or consequence of that observation. *Choice C* is incorrect because "nevertheless" illogically signals that the action described in this sentence occurs despite the previous observation that the dish had a calming effect. Instead, the action is a result or consequence of that observation. *Choice D* is incorrect because "likewise" illogically signals that this sentence merely adds a second, similar detail to the previous observation that the dish had a calming effect. Instead, this sentence describes an action that is a result or consequence of that observation.

QUESTION 31

Choice D is the best answer. The sentence emphasizes a difference between baking soda and baking powder, noting that baking soda needs to be mixed with an acidic ingredient to produce carbon dioxide but baking powder doesn't.

Choice A is incorrect. The sentence focuses on what bakers use to make batters rise; it doesn't emphasize a difference between baking soda and baking powder. *Choice B* is incorrect. The sentence provides a general description of baking soda

and baking powder; it doesn't emphasize a difference between them. *Choice C* is incorrect. The sentence explains what baking soda and honey are; it doesn't emphasize a difference between baking soda and baking powder.

QUESTION 32

Choice D is the best answer. The sentence effectively describes *Unwoven Light* to an audience unfamiliar with Park, noting that Soo Sunny Park is a Korean American artist and that the 2013 work consists of colorful prisms formed by light passing through iridescent tiles.

Choice A is incorrect. The sentence describes aspects of *Unwoven Light* but doesn't mention who Park is; it thus doesn't effectively describe the work to an audience unfamiliar with Park. *Choice B* is incorrect. Although the sentence indicates when the work was created and who Park is, it lacks descriptive details and thus doesn't effectively describe *Unwoven Light*. *Choice C* is incorrect. The sentence mentions Park and describes an aspect of *Unwoven Light*—the chain-link fence—but doesn't effectively describe the overall work to an audience unfamiliar with the artist.

QUESTION 33

Choice C is the best answer. The sentence effectively presents Tan's research to an audience unfamiliar with Angkor Wat, explaining the results of the research and identifying Angkor Wat as a temple in Cambodia.

Choice A is incorrect. While the sentence presents Tan's research, it fails to explain what Angkor Wat is for an audience unfamiliar with the temple. *Choice B* is incorrect. The sentence emphasizes the role that decorrelation stretch analysis played in Tan's research; it doesn't present the research, which would require specifying where it was conducted. *Choice D* is incorrect. While the sentence explains what Angkor Wat is, it fails to present Tan's research.

Reading and Writing

Module 2

(33 questions)

QUESTION 1

Choice D is the best answer because it most logically completes the text's discussion of the fashion resale market's continued growth. As used in this context, "predicted" means forecast, or indicated that something would happen in the future. The text indicates that the fashion resale market made a lot of money in 2019 and that some analysts expected the market to continue to grow. This context suggests that the analysts believed that the fashion resale market was going to make more money than it had already made, with the analysts indicating that revenues would more than double by 2028.

Choice A is incorrect because it wouldn't make sense in context to say that some analysts "produced," or manufactured or brought about, the increase in future revenues of the fashion resale market. The analysts themselves couldn't have brought about the future revenue growth, since, as the text suggests, they were merely in the position of drawing conclusions about future fashion resale market revenue based on 2019 revenue. *Choice B* is incorrect because the text indicates that some analysts expected the fashion resale market to continue to grow in the future, not that they "denied," or rejected, this notion. Nothing in the text supports the idea that these analysts thought the revenues wouldn't grow. *Choice C* is incorrect because the text indicates that some analysts expected the fashion resale market to continue to grow in the future, not that they "worried," or felt concerned, that revenue would significantly increase by 2028. Nothing in the text suggests that the analysts felt concerned about the increase; rather, the text suggests that the increase would represent a favorable outcome, since it would mean that the fashion resale market grew to generate even more revenue.

QUESTION 2

Choice D is the best answer because it most logically completes the text's discussion of delivering biomolecules to plant cells. In this context, "overcome" means to succeed in dealing with an obstacle. The text suggests that although it's difficult to move biomolecules through plant cell walls, Landry and her colleagues have shown that carbon nanotubes may be useful, since they can cross cell walls. This context conveys that Landry and her colleagues think it's possible, using carbon nanotubes, to succeed in dealing with the obstacle of transmitting biomolecules to plant cells.

Choice A is incorrect because it wouldn't make sense in context to say that Landry and her colleagues have shown that it may be possible to "conceptualize," or form an idea of, the difficulty of transmitting biomolecules through the walls of plant cells. The text presents this difficulty as a known problem that Landry and her colleagues think they may have solved, not as a mysterious occurrence that they have yet to form ideas about. *Choice B* is incorrect because the text suggests that Landry and her colleagues think it may be possible to successfully deal with the problem of transmitting biomolecules through the walls of plant cells, not that Landry and her colleagues think it may be possible to "neglect," or simply to disregard and ignore the problem. *Choice C* is incorrect because it wouldn't make sense in context to say that Landry and her colleagues have shown that it may be possible to "illustrate," or demonstrate, the difficulty of transmitting biomolecules through the walls of plant cells by using carbon nanotubes. According to the text, carbon nanotubes allow molecules to be transmitted to plant cells—something that is otherwise difficult to do. The text therefore presents carbon nanotubes as a way of possibly solving a problem, not as a means of demonstrating the problem.

QUESTION 3

Choice B is the best answer because it most logically completes the text's discussion of the work of particle physicists. In this context, "inspecting" means viewing closely in order to examine. The text indicates that as particle physicists, Arce and El-Khadra's work involves using advanced technology to "closely examine" subatomic particles. In other words, they use technology to inspect small parts of matter that can't be seen by the naked eye.

Choice A is incorrect because nothing in the text suggests that Arce and El-Khadra spend time "selecting," or choosing, subatomic particles for some purpose; the text simply states that the particle physicists use advanced technology to see and study the behavior of those tiny parts of matter. *Choice C* is incorrect because nothing in the text suggests that Arce and El-Khadra spend time "creating" subatomic particles, or bringing them into existence; the text simply states that the particle physicists use advanced technology to see and study the behavior of those tiny parts of matter. *Choice D* is incorrect. In this context, "deciding" would mean making a final choice or judgment about something. It wouldn't make sense to say that particle physicists get to choose what is and isn't visible to the naked eye, especially when the text presents it as fact that subatomic particles are "the smallest detectable parts of matter" and would therefore be invisible. The text focuses on Arce and El-Khadra's close observation of those particles, not on any decisions they might make.

QUESTION 4

Choice B is the best answer because it most logically completes the text's discussion of the fossilized bones of the hominin known as Little Foot. As used in this context, "comparable to" would mean similar to. The text indicates that the relationship between the fossilized clavicle and shoulder bones of Little Foot and the clavicle and shoulder bones of "frequent climbers," such as chimpanzees and gorillas, suggests that Little Foot had adapted to moving around in trees. This context suggests that the relationship between the fossilized bones of Little Foot and the bones of chimpanzees and gorillas is one of similarity—the Little Foot fossils are likely comparable to the modern ape bones.

Choice A is incorrect because if the fossilized bones of Little Foot were "surpassed by," or exceeded by or made inferior to, the bones of modern apes that are frequent climbers, it wouldn't suggest, as the text says, that Little Foot was adapted to moving around in trees. If anything, learning that Little Foot's clavicle and shoulder bones were surpassed by those of chimpanzees and gorillas would suggest that Little Foot was poorly adapted to climbing. *Choice C* is incorrect because if Little Foot's fossilized clavicle and shoulder bones were "independent of," or not influenced by or affiliated with, the bones of modern apes that climb often, it wouldn't suggest, as the text says, that Little Foot was adapted to moving around in trees. *Choice D* is incorrect because the text indicates that Little Foot's fossilized bones date to 3.6 million years ago, so they couldn't have been "obtained from," or acquired from, the bones of modern apes.

QUESTION 5

Choice B is the best answer because it most logically completes the text's discussion of Samuel R. Delany's character Rydra Wong. As used in this context, "atypical" would mean unrepresentative or not common. The text indicates that Wong is one of "nearly a dozen" characters in Delany's novels who are poets or writers. This context conveys that being a poet isn't an atypical occupation for a character in one of Delany's works.

Choice A is incorrect because "infallible" means to be accurate or without fault, which wouldn't make sense in context. The text focuses on the fact that Delany has written many characters who are poets and writers. This context suggests that the occupation isn't atypical for Delany, not that the occupation isn't infallible, or problematic. *Choice C* is incorrect because "lucrative" means to be profitable, which wouldn't make sense in context. If writing poet characters weren't profitable, it wouldn't be logical to explain this by citing that Delany gave many of his characters the same occupation. *Choice D* is incorrect because "tedious" means to be boring, which wouldn't make sense in context. The text focuses on the fact that Delany has written many characters who are poets and writers. This context suggests that the occupation isn't atypical for Delany, not that the occupation isn't tedious.

QUESTION 6

Choice B is the best answer because it most logically and precisely completes the text's discussion of Jeyifous's series of images for the 2020 exhibition. In this context, "created" means produced. The text explains that Jeyifous, a photographer and neurobiologist, photographed adults who had appeared as children in posters from the 1970s, then combined those photographs with magnified images of the adults' cells—a process that resulted in what he called "micro and macro portraiture." This context suggests that Jeyifous drew on his dual interests in photography and neurobiology to produce the images for display in the exhibition.

Choice A is incorrect because there's nothing in the text to suggest that Jeyifous "validated," or corroborated, the series of images. The text describes Jeyifous's process for composing the images but doesn't describe Jeyifous making an effort to evaluate the images for their artistic or scientific legitimacy. *Choice C* is incorrect because there's nothing in the text to suggest that Jeyifous "challenged," or disputed, an aspect of the images; rather, the focus of the text is on the inspiration behind the images and the method Jeyifous used to achieve them. *Choice D* is incorrect because the text indicates that Jeyifous made the images himself using a combination of photography and magnified pictures of cells, not that he "restored," or reconditioned, the images from a deteriorated state.

QUESTION 7

Choice A is the best answer because it most logically completes the text's discussion of Francis Cecil Sumner. As used in this context, "proponent of" means supporter of. The text says that Sumner helped to found the psychology department at historically Black Howard University in 1930. This is evidence that Sumner supported increasing the opportunity for Black students to study psychology.

Choice B is incorrect because the phrase "supplement to," or addition to, wouldn't make sense in context. The text discusses Sumner's efforts to increase the number of Black psychology students, but it doesn't make sense to describe him as an addition to his efforts. *Choice C* is incorrect because Sumner was already an accomplished psychologist himself when he helped to found the Howard University psychology department. While Black students were the beneficiaries of his efforts—that is, they received help because of his efforts—it wouldn't make sense in this context to describe Sumner as a "beneficiary of" opportunities, because he was the one doing the helping. *Choice D* is incorrect because founding a psychology department at Howard University wouldn't be a "distraction for" Sumner's aim to increase the opportunity for Black students to study psychology—that is, it wouldn't be something that draws Sumner's attention away from that goal, but rather the opposite.

QUESTION 8

Choice C is the best answer because it most logically completes the text's discussion of the legitimacy of the reigns of French monarchs such as Hugh Capet and Henry I. As used in this context, "buttress" means to strengthen or defend. The text indicates that regardless of whether a French monarch's reign was significant or uneventful, each monarch faced questions about his right to the throne. The text goes on to say that in order to understand the path of a French monarch's reign, it's important to understand what contributed to the monarch's ability to "hold the throne." This context suggests that French monarchs such as Hugh Capet and Henry I had to buttress, or defend, their right to be monarch.

Choice A is incorrect. Saying that a monarch who is faced with questions about the legitimacy of his reign was able to "reciprocate" his right to the French throne would mean that he either returned his right to the throne or that he responded in kind to the challenge. Neither of these meanings would make sense in context because the text focuses on people who did reign as French monarchs and defended their right to do so. *Choice B* is incorrect because it wouldn't make sense in context to discuss factors that enabled a monarch to "annotate," or add notes to or explain, his right to the French throne. Nothing in the text suggests that the monarchs were writing notes about their right to the throne; instead, faced with questions about the legitimacy of their reign, the monarchs defended their right. *Choice D* is incorrect because it wouldn't make sense in context to discuss factors that enabled a monarch to "disengage," or withdraw his right to the French throne. The text focuses on an examination of people who reigned as French monarchs, not on people who didn't choose to rule.

QUESTION 9

Choice C is the best answer because it best describes how the underlined sentence functions in the text as a whole. The first two sentences establish that birds of some species don't raise their own young; instead, they lay their eggs in the nests of birds of other species. The underlined sentence then states that female cuckoo birds engage in this behavior, having been observed specifically laying their eggs in other nests while the other birds are out finding food. According to the text, the cuckoo chicks are then raised by the other birds. Thus, the underlined sentence provides a particular detail about how female cuckoos carry out the behavior of laying eggs for other birds to raise.

Choice A is incorrect. Rather than mentioning a physical feature of female cuckoos, the underlined sentence introduces a specific behavior of female cuckoos: laying eggs in the nests of birds of other species when the other birds are away. The only reference to physical features is the last sentence's general mention of cuckoo chicks looking different from chicks of other species. *Choice B* is incorrect because the underlined sentence refers to the nests of birds other than cuckoos and doesn't describe how any nests look, cuckoo or otherwise. Instead, the sentence addresses how female cuckoos use other birds' nests. *Choice D* is incorrect because the underlined sentence describes only female cuckoo behavior (laying eggs in the nests of birds of other species when the other birds are away); it's the last sentence of the text that addresses the other birds' reaction, indicating that those birds usually raise the cuckoo chicks once they've hatched.

QUESTION 10

Choice A is the best answer because it explains how the researchers determined the level of surprise displayed by the cats in the study. The text states that Saho Takagi and colleagues played recordings of the voice of each cat's owner and measured how surprised the cat was by the recording based on how it moved its ears and head.

Choice B is incorrect because, as the text explains, the recordings played for each cat in the study were of the voice of the cat's owner, not a stranger's voice. *Choice C* is incorrect because the text explains that during the study, the cats didn't interact directly with their owners; instead, the cats listened to recordings of their owners' voices. *Choice D* is incorrect because the text doesn't indicate that the researchers monitored the cats' movement around the room in which the study was conducted.

QUESTION 11

Choice A is the best answer because it describes an experimental outcome that would most directly weaken the student's hypothesis. According to the text, the student hypothesizes that *Brassica rapa parachinensis* (choy sum) will benefit more from acidic soil than it will from neutral soil. The text then explains that the student planted 16 choy sum seeds in potting soil with coffee grounds added to increase acidity and another 16 seeds in soil without coffee grounds as a control (a group identical to the experimental group except for the experimental modification being tested). If the hypothesis were correct, the plants in the more acidic soil-and-coffee-grounds mixture would grow faster than those in the control group. However, choice A proposes a scenario in which the plants in soil without coffee grounds were "significantly taller" than those in the more acidic mixture—an outcome that weakens the hypothesis that higher acidity is beneficial to the plants' growth.

Choice B is incorrect. If the choy sum planted in the neutral soil produced less plant matter and therefore weighed less than the choy sum planted in the acidic soil-and-coffee-grounds mixture, this finding would strengthen the student's hypothesis, not weaken it. *Choice C* is incorrect. If seeds planted in neutral soil (without coffee grounds) sprouted significantly later than seeds planted in the acidic soil-and-coffee-grounds mixture, this finding would strengthen, not weaken, the student's hypothesis that acidic soil benefits choy sum. *Choice D* is incorrect. If seeds planted in the neutral soil (without coffee grounds) sprouted significantly fewer plants than seeds planted in the acidic soil-and-coffee-grounds mixture did, this finding would strengthen, not weaken, the student's hypothesis that choy sum benefits from acidic soil.

QUESTION 12

Choice B is the best answer because it most effectively illustrates the claim in the text that in describing the teenaged girl, Mansfield contrasts the character's pleasant appearance with her unpleasant attitude. In the quotation, Mansfield describes the teenager as having a "lovely nose" (a compliment about her appearance) but also as treating her makeup puff "as though she loathed it" (a judgment suggesting her unpleasant attitude).

Choice A is incorrect because the teenager's reaction to the flowers doesn't make it clear that she has an unpleasant attitude, and nothing in the quotation indicates that any part of her appearance is pleasant. *Choice C* is incorrect because the quotation suggests that the teenager has an unpleasant attitude (being upset with the location and leaving the table before the narrator has paid for the meal) but doesn't give any indication that she has a pleasant appearance. *Choice D* is incorrect because the quotation suggests that the teenager may have an unpleasant attitude (lowering her eyes, wincing, and sitting in silence) but doesn't give any indication that any part of her appearance is pleasant.

QUESTION 13

Choice D is the best answer because it uses data from the graph to effectively illustrate the text's claim about general economic policy uncertainty in the United Kingdom. The graph presents values for economic policy uncertainty in tax and public spending policy, trade policy, and general economic policy in the UK from 2005 to 2010. The graph shows that in 2005, the value for general economic policy uncertainty (approximately 90) was substantially lower than the value for uncertainty about trade policy specifically (approximately 160). It also shows that in 2010, the value for general economic policy uncertainty (approximately 120) was substantially higher than the value for uncertainty about trade policy (approximately 70). The substantial differences between these values in 2005 and 2010 support the claim that a general measure may not fully reflect uncertainty about specific areas of policy.

Choice A is incorrect because the graph shows that the level of general economic policy uncertainty was similar to the level of uncertainty about tax and public spending policy in both 2005 (with values of approximately 90 and 100, respectively) and 2009 (with values of approximately 80 and 75, respectively). *Choice B* is incorrect because the graph shows that general economic policy uncertainty was higher than uncertainty about tax and public spending policy in 2006, 2007, and 2009, not that it was lower each year from 2005 to 2010. *Choice C* is incorrect because the graph shows that general economic policy uncertainty reached its highest level in 2010, which was when uncertainty about tax and public spending policy also reached its highest level, not its lowest level.

QUESTION 14

Choice C is the best answer because it presents the finding that, if true, would most strongly support Tannen's hypothesis. According to the text, Tannen's hypothesis is that multiple perspectives presented in a noncompetitive format is more informative than a debate between opposing viewpoints is. If participants who saw a panel of three commentators with various views about an issue answered more questions about the issue correctly than did participants who saw a debate, that would support Tannen's hypothesis since it would show that participants who heard multiple varied perspectives were better informed than were participants who heard a debate between opposing viewpoints.

Choice A is incorrect because finding that participants perceived commentators in the debate as more knowledgeable than commentators in the panel is irrelevant to Tannen's hypothesis, which is that presenting multiple perspectives on an issue is more informative to the audience than presenting opposing views of the issue is. Participants' perception of how knowledgeable panelists are has no bearing on how much participants learn from the panelists. *Choice B* is incorrect because finding that participants perceived commentators in the panel as more knowledgeable than a single commentator is irrelevant to Tannen's hypothesis, which is that presenting multiple perspectives on an issue is more informative to the audience than presenting opposing views of the issue is. Participants' perception of how knowledgeable panelists are has no bearing on how much participants learn from the panelists, and Tannen's hypothesis says nothing about how informative single commentators are. *Choice D* is incorrect because finding that participants who watched a single commentator answered more questions correctly than participants who watched the debate did wouldn't be relevant to Tannen's hypothesis, which is that hearing multiple varying perspectives is more informative than hearing a debate. Tannen's hypothesis says nothing about how informative single commentators are.

QUESTION 15

Choice C is the best answer because it most effectively uses a quotation from *King Lear* to illustrate the claim that King Lear expresses regret for his actions. In the quotation, Lear describes striking himself on the head—the same act he's engaged in as he speaks, and one that suggests he's deeply upset with himself. Referring to himself in the second person (with "thy"), the character exclaims "Beat at this gate that let thy folly in / And thy dear judgement out!" Lear refers metaphorically to his own mind as a gate that has allowed folly, or poor judgement, to enter and good judgement to escape. This suggests that Lear regrets his attempts to test his three daughters' devotion to him, regarding those attempts as examples of the folly that has entered the gate of his mind.

Choice A is incorrect because this quotation doesn't express King Lear's sense of regret over his own actions; instead, it expresses his belief that the harm that others have done to him (or the extent to which they have "sinned against" him) outweighs whatever harm he himself has caused by "sinning." *Choice B* is incorrect because this quotation doesn't express King Lear's sense of regret over his own actions; instead, it expresses his thoughts about an approaching storm ("this tempest"), which he believes "will not give [him] leave to ponder," or time to consider, the harm that he will continue to experience ("things" that "would hurt [him] more"). *Choice D* is incorrect because this quotation expresses King Lear's vow to commit terrible actions (or "things" that "shall be / The terrors of the earth") in the future, not his regret over actions that he's already taken.

QUESTION 16

Choice A is the best answer because it most logically completes the text's discussion of the relative appeal of different kinds of plays by Shakespeare to today's audiences. According to the text, Shakespeare's tragedies address broad themes that continue to appeal to today's audiences. Indeed, the text suggests that these themes are timeless, as illustrated by the example of *Romeo and Juliet*, which the text states is still read and widely performed despite being set in the Italy of Shakespeare's time. In contrast, the text indicates that audiences and readers may need to be familiar with several centuries of English history in order to understand Shakespeare's history plays. Because many theatergoers and readers are unlikely to possess such extensive historical knowledge, it follows that they are likely to find Shakespeare's history plays less engaging than his more accessible tragedies.

Choice B is incorrect because the text never introduces a comparison between Shakespeare's tragedies and twentieth-century plays, only between Shakespeare's tragedies and his history plays. Since twentieth-century plays aren't mentioned, there's no basis in the text for the idea that some of Shakespeare's tragedies are more relevant than twentieth-century plays to today's audiences. *Choice C* is incorrect. Although the text indicates that *Romeo and Juliet* is thematically accessible to today's audiences, it doesn't suggest that *Romeo and Juliet* is more accessible than Shakespeare's other tragedies. Rather, the text presents *Romeo and Juliet* as an example to support the idea that Shakespeare's tragedies hold continued appeal for today's readers and theatergoers. *Choice D* is incorrect. Although experts in English history would likely possess the knowledge needed to understand Shakespeare's history plays, the text never mentions such experts or suggests that they would enjoy the history plays more than Shakespeare's other works.

QUESTION 17

Choice B is the best answer because it presents the conclusion that most logically follows from the text's discussion of Ancestral Puebloans' migration to the Rio Grande Valley. The text states that in the late 1200s C.E., the Ancestral Puebloan civilization abandoned villages in its original homeland, which included the Mesa Verde site. The text goes on to say that recent genetic analysis has demonstrated that the modern turkey population in the Rio Grande Valley descends partly from the ancient turkeys raised at Mesa Verde, and that the genetic markers shared by the two turkey populations first appeared at Mesa Verde only after 1280 C.E. Therefore, it can reasonably be concluded that some Ancestral Puebloans migrated to the Rio Grande Valley in the late 1200s and carried their agricultural practices—including the farming of turkeys— to their new home.

Choice A is incorrect because the text never compares the condition of the Rio Grande Valley's terrain to that of Mesa Verde's terrain, either in the present or in the past. *Choice C* is incorrect. Although genetic analysis has demonstrated that the modern turkey population in the Rio Grande valley descended in part from the turkey population raised by the Ancestral Puebloans of Mesa Verde before their migration to the valley in 1280, this finding doesn't eliminate the possibility that Indigenous peoples living in the valley before 1280 might also have farmed turkeys. *Choice D* is incorrect. The text doesn't consider the possibility that before their migration to the Rio Grande Valley after 1280, the Ancestral Puebloans of Mesa Verde might have adopted turkey farming from an outside Indigenous civilization in another region; instead, the text provides evidence suggesting that the Ancestral Puebloans brought turkey farming to another region— the Rio Grande Valley—after 1280.

QUESTION 18

Choice D is the best answer because it presents the conclusion that most logically follows from the text's discussion of the challenge researchers face when studying the effects of holding elected office on a person's behavior. The text explains that it's hard for researchers to test for the effects that elected office has on people because finding people to serve as a control group is difficult. The text indicates that a control group needs to be made up of people who share characteristics of the group being tested but don't have the variable being tested (in this case, holding elected office). Because researchers aren't able to influence who wins elections, they're also unable to determine who would serve as an appropriately similar member of a control group. Thus, it logically follows that researchers will find it difficult to identify a group of people who can function as an appropriate control group for their studies.

Choice A is incorrect because the text focuses on the struggle to put together a control group for experiments; it doesn't suggest that finding information about politicians' behavior is difficult. *Choice B* is incorrect because the experiments mentioned in the text are testing the effects of holding elected office on a person's behavior. Studying people who have already held elected office wouldn't provide an opportunity to note any behavioral changes that the position might cause. *Choice C* is incorrect because the text defines people in a control group as those "who are otherwise similar to the office-holders"; selecting people who differ from the office-holders wouldn't fit the criteria for an appropriate control group.

QUESTION 19

Choice C is the best answer. The convention being tested is the use of plural and possessive nouns. The plural nouns "stories" and "immigrants" correctly indicate that the memoir tells multiple stories of multiple immigrants.

Choice A is incorrect because the context requires the plural noun "stories," not the singular possessive noun "story's." *Choice B* is incorrect because the context requires the plural nouns "stories" and "immigrants," not the singular possessive noun "story's" and the plural possessive noun "immigrants'." *Choice D* is incorrect because the context requires the plural nouns "stories" and "immigrants," not the plural possessive noun "stories'" and the singular possessive noun "immigrant's."

QUESTION 20

Choice A is the best answer. The convention being tested is punctuation between a preposition and its complement. No punctuation is needed between the preposition "of" and its complement, the noun phrase "healing, self-discovery, and memory."

Choice B is incorrect because no punctuation is needed between a preposition and its complement. *Choice C* is incorrect because no punctuation is needed between a preposition and its complement. *Choice D* is incorrect because no punctuation is needed between a preposition and its complement.

QUESTION 21

Choice B is the best answer. The convention being tested is the use and punctuation of an integrated relative clause. This choice correctly uses the relative pronoun "that" and no punctuation to create an integrated relative clause that provides essential information about the noun phrase ("a book packaging company") that it modifies.

Choice A is incorrect because it doesn't use a relative pronoun to link the verb phrase beginning with "specializes" to the noun phrase that it modifies ("a book packaging company"). *Choice C* is incorrect because it doesn't use a relative pronoun to link the verb phrase beginning with "specializes" to the noun phrase that it modifies ("a book packaging company"). *Choice D* is incorrect because no punctuation is needed between the integrated relative clause beginning with "that specializes" and the noun phrase that it modifies ("a book packaging company").

QUESTION 22

Choice D is the best answer. The convention being tested is the punctuation of a supplementary element within a sentence. The comma after "(^{13}C)" pairs with the comma after "isotope" to separate the supplementary element "carbon-13 (^{13}C)" from the rest of the sentence. This supplementary element defines the "rare carbon isotope," and the pair of commas indicates that this element could be removed without affecting the grammatical coherence of the sentence.

Choice A is incorrect because it fails to use appropriate punctuation to separate the supplementary element "carbon-13 (^{13}C)" from the rest of the sentence. *Choice B* is incorrect because it fails to use appropriate punctuation to separate the supplementary element "carbon-13 (^{13}C)" from the rest of the sentence. *Choice C* is incorrect because it fails to use appropriate punctuation to separate the supplementary element "carbon-13 (^{13}C)" from the rest of the sentence. The comma after "carbon-13" isn't necessary because the parentheses around "^{13}C" already separate this element from the rest of the sentence.

QUESTION 23

Choice D is the best answer. The convention being tested is punctuation use between sentences. In this choice, the period after "walls" is used correctly to mark the boundary between the first sentence ("In...walls") and the second sentence ("With…techniques"), which starts with a supplementary phrase.

Choice A is incorrect because it results in a comma splice. A comma can't be used in this way to mark the boundary between sentences. *Choice B* is incorrect because it results in a run-on sentence. The sentences ("In...walls" and "with... paintings") are fused without punctuation and/or a conjunction. *Choice C* is incorrect. Without a comma preceding it, the conjunction "so" can't be used in this way to join sentences.

QUESTION 24

Choice A is the best answer. The convention being tested is the use of finite and nonfinite verb forms within a sentence. The nonfinite to-infinitive "to forge" is correctly used to form a nonfinite (infinitive) clause that explains why the chemists re-created and reprogrammed the DNA-cleaving bacteria.

Choice B is incorrect. Without a comma separating the main clause ("chemists... bacteria") from the participle "forging," this choice illogically suggests that the bacteria are forging a tool, which doesn't make sense. *Choice C* is incorrect. Without a coordinating conjunction such as "and" placed before it, the finite past tense verb "forged" can't be used in this way to describe the chemists' actions. *Choice D* is incorrect. If read as a finite verb, the present progressive verb "forging" isn't consistent with the past tense verbs used in this sentence to describe the actions of the chemists. If read as a nonfinite verb, the participle "forging" can't be used in this way because there is no following main clause for it to modify.

QUESTION 25

Choice B is the best answer. The convention being tested is subject-modifier placement. This choice makes the noun phrase "the bioswales" the subject of the sentence and places it immediately after the modifying phrase "By reducing… sewers." In doing so, this choice clearly establishes that the bioswales—and not another noun in the sentence—are reducing runoff flowing into city sewers.

Choice A is incorrect because it results in a dangling modifier. The placement of the noun phrase "the mitigation…waterways" immediately after the modifying phrase results in unclear modification. The resulting sentence makes it hard to determine what is responsible for "reducing the runoff": the bioswales or some other noun in the sentence. *Choice C* is incorrect because it results in a dangling modifier. The placement of the noun phrase "the bioswales' mitigation…waterways" immediately after the modifying phrase results in unclear modification. The resulting sentence makes it hard to determine what is responsible for "reducing the runoff": the bioswales or some other noun in the sentence. *Choice D* is incorrect because it results in a dangling modifier. The placement of the noun phrase "street flooding and the resulting pollution" immediately after the modifying phrase illogically suggests that the "flooding and pollution" are reducing runoff flowing into city sewers.

QUESTION 26

Choice B is the best answer. The convention being tested is punctuation use between a main clause and a supplementary phrase. In this choice, a colon is correctly used to mark the boundary between the main clause ("A study… continents") and the supplementary phrase ("geological…above") and to introduce the following explanation of the origin of Earth's continents.

Choice A is incorrect because it fails to mark the boundary between the main clause ("A study…continents") and the supplementary phrase ("geological… above") with appropriate punctuation. *Choice C* is incorrect because a semicolon can't be used in this way to join the main clause ("A study…continents") and the supplementary phrase ("geological…above"). A semicolon is conventionally used to join two main clauses, whereas a colon is conventionally used to introduce an element that explains or amplifies the information in the preceding clause, making it the better choice in this context. *Choice D* is incorrect because it results in a rhetorically unacceptable sentence fragment beginning with "geological."

QUESTION 27

Choice A is the best answer. "Afterward" logically signals that the events described in this sentence—the CEO's public acknowledgment and apology—occurred after the rocket booster's failure and are part of a chronological sequence of events.

Choice B is incorrect because "additionally" illogically signals that the events described in this sentence merely occurred in addition to the rocket booster's failure. Instead, they occurred after the rocket booster's failure and are part of a chronological sequence of events. *Choice C* is incorrect because "indeed" illogically signals that the events described in this sentence emphasize or strengthen a statement made in the previous sentence. Instead, they occurred after the rocket booster's failure and are part of a chronological sequence of events. *Choice D* is incorrect because "similarly" illogically signals that the events described in this sentence are similar to the rocket booster's failure. Instead, they occurred after the rocket booster's failure and are part of a chronological sequence of events.

QUESTION 28

Choice A is the best answer. "Alternatively" logically signals that the soil decontamination method described in this sentence—removing toxic metals from the soil via phytoremediation—offers an alternative to the previously described method (removing the contaminated soil from the ground).

Choice B is incorrect because "specifically" illogically signals that the soil decontamination method described in this sentence specifies or elaborates on an aspect of the previously described method (removing the contaminated soil from the ground). Instead, phytoremediation is an alternative to that method. *Choice C* is incorrect because "for example" illogically signals that the soil decontamination method described in this sentence is an example of the previously described method (removing the contaminated soil from the ground). Instead, phytoremediation is an alternative to that method. *Choice D* is incorrect because "as a result" illogically signals that the soil decontamination method described in this sentence is a result or consequence of the previously described method (removing the contaminated soil from the ground). Instead, phytoremediation is an alternative to that method.

QUESTION 29

Choice C is the best answer. The sentence explains an advantage of the Hanke-Henry calendar, noting that it supports more predictable scheduling than does the Gregorian calendar and describing how it does so (by having calendar dates occur on the same day each year).

Choice A is incorrect. The sentence compares the number of days in the Gregorian and Hanke-Henry calendars; it doesn't explain an advantage of the Hanke-Henry calendar. *Choice B* is incorrect. While the sentence refers to a possible reason to adopt the Hanke-Henry calendar—that doing so would help solve a problem with the Gregorian calendar—it doesn't identify the problem or the solution and thus doesn't explain the advantage of the Hanke-Henry calendar. *Choice D* is incorrect. The sentence describes the origins of the Hanke-Henry calendar; it doesn't explain an advantage of it.

QUESTION 30

Choice C is the best answer. The sentence effectively presents the influence theory to an audience unfamiliar with the Haudenosaunee Confederacy, explaining the theory's position that the Great Law of Peace influenced the US Constitution while avoiding mention of the Haudenosaunee Confederacy itself.

Choice A is incorrect. The sentence broadly emphasizes Johansen's ideas about the Great Law of Peace; it doesn't identify the influence theory or effectively present it. *Choice B* is incorrect. The sentence emphasizes one fact that supports the influence theory; it doesn't effectively present the theory to an audience unfamiliar with the Haudenosaunee Confederacy. *Choice D* is incorrect. The sentence makes a broad generalization about Native people's influence on the founding of the US; it doesn't effectively present the influence theory.

QUESTION 31

Choice A is the best answer. Noting that the Sun (9,800°F) is hotter than most stars within 10 parsecs of it, the sentence emphasizes how hot the Sun is relative to nearby stars.

Choice B is incorrect. The sentence explains that astronomer Todd Henry determined the classifications for the Sun and several other stars nearby; it doesn't emphasize how hot the Sun is relative to nearby stars. *Choice C* is incorrect. The sentence explains that the majority of stars near the Sun are classified as K or M stars; it doesn't indicate the Sun's temperature or emphasize how hot it is relative to nearby stars. *Choice D* is incorrect. While the sentence indicates that the Sun is classified differently than most nearby stars due to its surface temperature, it doesn't emphasize how hot the Sun is relative to nearby stars.

QUESTION 32

Choice A is the best answer. The sentence effectively introduces Cathryn Halverson's book to an audience already familiar with the *Atlantic Monthly*, noting the title of Halverson's book and describing its content without providing background information about the *Atlantic Monthly*.

Choice B is incorrect. The sentence introduces the *Atlantic Monthly* and mentions that it's referred to in Cathryn Halverson's book title; it doesn't effectively introduce Halverson's book. *Choice C* is incorrect. The sentence assumes that the audience is unfamiliar with the *Atlantic Monthly*, providing background information about the magazine; it doesn't effectively introduce Halverson's book to an audience already familiar with the *Atlantic Monthly*. *Choice D* is incorrect. While the sentence assumes that the audience is familiar with the *Atlantic Monthly*, it doesn't effectively introduce Cathryn Halverson's book.

QUESTION 33

Choice B is the best answer. The sentence emphasizes a similarity between the two ways a magnificent frigatebird acquires food, noting that neither way requires the seabird to dive into the water.

Choice A is incorrect. The sentence describes how a magnificent frigatebird captures prey without diving into water; it doesn't emphasize a similarity between the two ways the seabird acquires food. *Choice C* is incorrect. The sentence notes the term used to describe one of the two ways that magnificent frigatebirds acquire food; it doesn't emphasize a similarity between the two ways. *Choice D* is incorrect. The sentence describes the two ways that a magnificent frigatebird acquires food; it doesn't emphasize a similarity between the two ways.

Math

Module 1
(27 questions)

QUESTION 1

Choice B is correct. The height of each bar in the bar graph given represents the number of students that voted for the activity specified at the bottom of the bar. The bar for activity 3 has a height that is between 35 and 40. In other words, the number of students that chose activity 3 is between 35 students and 40 students. Of the given choices, 39 is the only value between 35 and 40. Therefore, 39 students chose activity 3.

Choice A is incorrect and may result from conceptual errors. *Choice C* is incorrect. This is the number of students that chose activity 5, not activity 3. *Choice D* is incorrect and may result from conceptual errors.

QUESTION 2

Choice A is correct. Let x represent the percentage of 300 that is 75. This can be written as $\frac{x}{100}(300)=75$, or $3x=75$. Dividing both sides of this equation by 3 yields $x=25$. Therefore, 25% of 300 is 75.

Choice B is incorrect. 50% of 300 is 150, not 75. *Choice C* is incorrect. 75% of 300 is 225, not 75. *Choice D* is incorrect. 225% of 300 is 675, not 75.

QUESTION 3

Choice B is correct. Multiplying the left- and right-hand sides of the given equation by 25 yields $x^2=900$. Taking the square root of the left- and right-hand sides of this equation yields $x=30$ or $x=-30$. Of these two solutions, only 30 is given as a choice.

Choice A is incorrect. This is a solution to the equation $x^2=36$. *Choice C* is incorrect and may result from conceptual or calculation errors. *Choice D* is incorrect and may result from conceptual or calculation errors.

QUESTION 4

Choice D is correct. The given phrase "8 times a number x" can be represented by the expression $8x$. The given phrase "3 more than" indicates an increase of 3 to a quantity. Therefore "3 more than 8 times a number x" can be represented by the expression $8x+3$. Since it's given that 3 more than 8 times a number x is equal to 83, it follows that $8x+3$ is equal to 83, or $8x+3=83$. Therefore, the equation that represents this situation is $8x+3=83$.

Choice A is incorrect. This equation represents 3 times the quantity 8 times a number x is equal to 83. *Choice B* is incorrect. This equation represents 8 times a number x is equal to 3 more than 83. *Choice C* is incorrect. This equation represents 8 more than 3 times a number x is equal to 83.

QUESTION 5

Choice A is correct. It's given that t represents the number of monthly deposits. In the given function $f(t)=100+25t$, the coefficient of t is 25. This means that for every increase in the value of t by 1, the value of $f(t)$ increases by 25. It follows that with each monthly deposit, the amount in Hana's bank account increased by \$25.

Choice B is incorrect. Before Hana made any monthly deposits, the amount in her bank account was \$100. *Choice C* is incorrect. After 1 monthly deposit, the amount in Hana's bank account was \$125. *Choice D* is incorrect and may result from conceptual errors.

QUESTION 6

The correct answer is 9. It's given that the customer spent \$27 to purchase oranges at \$3 per pound. Therefore, the number of pounds of oranges the customer purchased is $\$27\left(\frac{1\text{ pound}}{\$3}\right)$, or 9 pounds.

QUESTION 7

The correct answer is 10. It's given that the cost for the entire purchase was \$27 after a coupon was used for \$63 off the entire purchase. Adding the amount of the coupon to the purchase price yields $27+63=90$. Thus, the cost for the entire purchase before using the coupon was \$90. It's given that Nasir bought 9 storage bins. The original price for 1 storage bin can be found by dividing the total cost by 9. Therefore, the original price, in dollars, for 1 storage bin is $\frac{90}{9}$, or 10.

QUESTION 8

Choice A is correct. An equation that defines a linear function f can be written in the form $f(x)=mx+b$, where m and b are constants. It's given in the table that when $x=0$, $f(x)=29$. Substituting 0 for x and 29 for $f(x)$ in the equation $f(x)=mx+b$ yields $29=m(0)+b$, or $29=b$. Substituting 29 for b in the equation $f(x)=mx+b$ yields $f(x)=mx+29$. It's also given in the table that when $x=1$, $f(x)=32$. Substituting 1 for x and 32 for $f(x)$ in the equation

$f(x)=mx+29$ yields $32=m(1)+29$, or $32=m+29$. Subtracting 29 from both sides of this equation yields $3=m$. Substituting 3 for m in the equation $f(x)=mx+29$ yields $f(x)=3x+29$.

Choice B is incorrect and may result from conceptual or calculation errors. *Choice C* is incorrect and may result from conceptual or calculation errors. *Choice D* is incorrect and may result from conceptual or calculation errors.

QUESTION 9

Choice B is correct. In similar triangles, corresponding angles are congruent. It's given that right triangles PQR and STU are similar, where angle P corresponds to angle S. It follows that angle P is congruent to angle S. In the triangles shown, angle R and angle U are both marked as right angles, so angle R and angle U are corresponding angles. It follows that angle Q and angle T are corresponding angles, and thus, angle Q is congruent to angle T. It's given that the measure of angle Q is $18°$, so the measure of angle T is also $18°$. Angle U is a right angle, so the measure of angle U is $90°$. The sum of the measures of the interior angles of a triangle is $180°$. Thus, the sum of the measures of the interior angles of triangle STU is 180 degrees. Let s represent the measure, in degrees, of angle S. It follows that $s+18+90=180$, or $s+108=180$. Subtracting 108 from both sides of this equation yields $s=72$. Therefore, if the measure of angle Q is 18 degrees, then the measure of angle S is 72 degrees.

Choice A is incorrect. This is the measure of angle T. *Choice C* is incorrect and may result from conceptual or calculation errors. *Choice D* is incorrect. This is the sum of the measures of angle S and angle U.

QUESTION 10

Choice D is correct. The data points suggest that as the variable x increases, the variable y decreases, which implies that an appropriate linear model for the data has a negative slope. The data points also show that when x is close to 0, y is greater than 9. Therefore, the y-intercept of the graph of an appropriate linear model has a y-coordinate greater than 9. The graph of an equation of the form $y=a+bx$, where a and b are constants, has a y-intercept with a y-coordinate of a and has a slope of b. Of the given choices, only choice D represents a graph that has a negative slope, -0.9, and a y-intercept with a y-coordinate greater than 9, 9.4.

Choice A is incorrect. The graph of this equation has a positive slope, not a negative slope, and a y-intercept with a y-coordinate less than 1, not greater than 9. *Choice B* is incorrect. The graph of this equation has a y-intercept with a y-coordinate less than 1, not greater than 9. *Choice C* is incorrect. The graph of this equation has a positive slope, not a negative slope.

QUESTION 11

Choice A is correct. The number of birds can be found by calculating the value of b when $r=16$ in the given equation. Substituting 16 for r in the given equation

yields $2.5b+5(16)=80$, or $2.5b+80=80$. Subtracting 80 from both sides of this equation yields $2.5b=0$. Dividing both sides of this equation by 2.5 yields $b=0$. Therefore, if the business cares for 16 reptiles on a given day, it can care for 0 birds on this day.

Choice B is incorrect and may result from conceptual or calculation errors.
Choice C is incorrect and may result from conceptual or calculation errors.
Choice D is incorrect and may result from conceptual or calculation errors.

QUESTION 12

Choice C is correct. An equation of a line can be written in the form $y=mx+b$, where m is the slope of the line and $(0, b)$ is the y-intercept of the line. The line shown passes through the point $(0, -8)$, so $b=-8$. The line shown also passes through the point $(-8, 0)$. The slope, m, of a line passing through two points (x_1, y_1) and (x_2, y_2) can be calculated using the equation $m=\frac{y_2-y_1}{x_2-x_1}$. For the points $(0, -8)$ and $(-8, 0)$, this gives $m=\frac{(-8)-0}{0-(-8)}$, or $m=-1$. Substituting -8 for b and -1 for m in $y=mx+b$ yields $y=(-1)x+(-8)$, or $y=-x-8$. Therefore, an equation of the graph shown is $y=-x-8$.

Choice A is incorrect. This is an equation of a line with a slope of -2, not -1.
Choice B is incorrect. This is an equation of a line with a slope of 1, not -1.
Choice D is incorrect. This is an equation of a line with a slope of 2, not -1.

QUESTION 13

The correct answer is $\frac{1}{5}$. Since the number 5 can also be written as $\frac{5}{1}$, the given equation can also be written as $\frac{x}{8}=\frac{5}{1}$. This equation is equivalent to $\frac{8}{x}=\frac{1}{5}$. Therefore, the value of $\frac{8}{x}$ is $\frac{1}{5}$. Note that 1/5 and .2 are examples of ways to enter a correct answer.

Alternate approach: Multiplying both sides of the equation $\frac{x}{8}=5$ by 8 yields $x=40$. Substituting 40 for x into the expression $\frac{8}{x}$ yields $\frac{8}{40}$, or $\frac{1}{5}$.

QUESTION 14

The correct answer is 80. Subtracting the second equation in the given system from the first equation yields $(24x+y)-(6x+y)=48-72$, which is equivalent to $24x-6x+y-y=-24$, or $18x=-24$. Dividing each side of this equation by 3 yields $6x=-8$. Substituting -8 for $6x$ in the second equation yields $-8+y=72$. Adding 8 to both sides of this equation yields $y=80$.

Alternate approach: Multiplying each side of the second equation in the given system by 4 yields $24x+4y=288$. Subtracting the first equation in the given system from this equation yields $(24x+4y)-(24x+y)=288-48$, which is

equivalent to $24x-24x+4y-y=240$, or $3y=240$. Dividing each side of this equation by 3 yields $y=80$.

QUESTION 15

Choice D is correct. The equation that defines line t in the *xy*-plane can be written in slope-intercept form $y=mx+b$, where m is the slope of line t and $(0, b)$ is its *y*-intercept. It's given that line t has a slope of $-\frac{1}{3}$. Therefore, $m=-\frac{1}{3}$. Substituting $-\frac{1}{3}$ for m in the equation $y=mx+b$ yields $y=-\frac{1}{3}x+b$, or $y=-\frac{x}{3}+b$. It's also given that line t passes through the point $(9, 10)$. Substituting 9 for x and 10 for y in the equation $y=-\frac{x}{3}+b$ yields $10=-\frac{9}{3}+b$, or $10=-3+b$. Adding 3 to both sides of this equation yields $13=b$. Substituting 13 for b in the equation $y=-\frac{x}{3}+b$ yields $y=-\frac{x}{3}+13$.

Choice A is incorrect and may result from conceptual or calculation errors. *Choice B* is incorrect. This equation defines a line that has a slope of 9, not $-\frac{1}{3}$, and passes through the point $(0, 10)$, not $(9, 10)$. *Choice C* is incorrect. This equation defines a line that passes through the point $(0, 10)$, not $(9, 10)$.

QUESTION 16

Choice B is correct. It's given that the function $f(x)=206(1.034)^x$ models the value, in dollars, of a certain bank account by the end of each year from 1957 through 1972, where x is the number of years after 1957. It follows that $f(x)$ represents the estimated value, in dollars, of the bank account x years after 1957. Since the value of $f(5)$ is the value of $f(x)$ when $x=5$, it follows that "$f(5)$ is approximately equal to 243" means that $f(x)$ is approximately equal to 243 when $x=5$. In the given context, this means that the value of the bank account is estimated to be approximately 243 dollars 5 years after 1957. Therefore, the best interpretation of the statement "$f(5)$ is approximately equal to 243" in this context is the value of the bank account is estimated to be approximately 243 dollars in 1962.

Choice A is incorrect and may result from conceptual errors. *Choice C* is incorrect and may result from conceptual errors. *Choice D* is incorrect and may result from conceptual errors.

QUESTION 17

Choice B is correct. It's given that the ratio of the rectangular region's length to its width is 35 to 10. This can be written as a proportion: $\frac{\text{length}}{\text{width}}=\frac{35}{10}$, or $\frac{\ell}{w}=\frac{35}{10}$. This proportion can be rewritten as $10\ell=35w$, or $\ell=3.5w$. If the width of the rectangular region increases by 7, then the length will increase by some number x in order to maintain this ratio. The value of x can be found by replacing ℓ with $\ell+x$ and w with $w+7$ in the equation, which gives $\ell+x=3.5(w+7)$. This equation can be rewritten using the distributive property as $\ell+x=3.5w+24.5$.

Since $\ell = 3.5w$, the right-hand side of this equation can be rewritten by substituting ℓ for $3.5w$, which gives $\ell + x = \ell + 24.5$, or $x = 24.5$. Therefore, if the width of the rectangular region increases by 7 units, the length must increase by 24.5 units in order to maintain the given ratio.

Choice A is incorrect. If the width of the rectangular region increases, the length must also increase, not decrease. *Choice C* is incorrect. If the width of the rectangular region increases, the length must also increase, not decrease. *Choice D* is incorrect. Since the ratio of the length to the width of the rectangular region is 35 to 10, if the width of the rectangular region increases by 7 units, the length would have to increase by a proportional amount, which would have to be greater than 7 units.

QUESTION 18

Choice A is correct. Let x represent the side length, in inches, of square P. It follows that the perimeter of square P is $4x$ inches. It's given that square Q has a perimeter that is 176 inches greater than the perimeter of square P. Thus, the perimeter of square Q is 176 inches greater than $4x$ inches, or $4x + 176$ inches. Since the perimeter of a square is 4 times the side length of the square, each side length of Q is $\frac{4x+176}{4}$, or $x + 44$ inches. Since the area of a square is calculated by multiplying the length of two sides, the area of square Q is $(x+44)(x+44)$, or $(x+44)^2$ square inches. It follows that function f is defined by $f(x) = (x+44)^2$.

Choice B is incorrect. This function represents a square with side lengths $(x+176)$ inches. *Choice C* is incorrect. This function represents a square with side lengths $(176x+44)$ inches. *Choice D* is incorrect. This function represents a square with side lengths $(176x+176)$ inches.

QUESTION 19

Choice C is correct. Dividing each side of the given equation by 2 yields $\frac{14x}{14y} = \frac{2\sqrt{w+19}}{2}$, or $\frac{x}{y} = \sqrt{w+19}$. Because it's given that each of the variables is positive, squaring each side of this equation yields the equivalent equation $\left(\frac{x}{y}\right)^2 = w + 19$. Subtracting 19 from each side of this equation yields $\left(\frac{x}{y}\right)^2 - 19 = w$, or $w = \left(\frac{x}{y}\right)^2 - 19$.

Choice A is incorrect. This equation isn't equivalent to the given equation. *Choice B* is incorrect. This equation isn't equivalent to the given equation. *Choice D* is incorrect. This equation isn't equivalent to the given equation.

QUESTION 20

The correct answer is 100. It's given that point O is the center of a circle and the measure of arc RS on the circle is $100°$. It follows that points R and S lie on the circle. Therefore, $\overline{OR}$ and $\overline{OS}$ are radii of the circle. A central angle is an angle

formed by two radii of a circle, with its vertex at the center of the circle. Therefore, $\angle ROS$ is a central angle. Because the degree measure of an arc is equal to the measure of its associated central angle, it follows that the measure, in degrees, of $\angle ROS$ is 100.

QUESTION 21

The correct answer is $\frac{361}{8}$. The rational exponent property is $\sqrt[n]{y^m} = y^{\frac{m}{n}}$, where $y > 0$, m and n are integers, and $n > 0$. This property can be applied to rewrite the given expression $6\sqrt[5]{3^5 x^{45}} \cdot \sqrt[8]{2^8 x}$ as $6\left(3^{\frac{5}{5}}\right)\left(x^{\frac{45}{5}}\right)\left(2^{\frac{8}{8}}\right)\left(x^{\frac{1}{8}}\right)$, or $6(3)(x^9)(2)\left(x^{\frac{1}{8}}\right)$. This expression can be rewritten by multiplying the constants, which gives $36(x^9)\left(x^{\frac{1}{8}}\right)$. The multiplication exponent property is $y^n \cdot y^m = y^{n+m}$, where $y > 0$. This property can be applied to rewrite the expression $36(x^9)\left(x^{\frac{1}{8}}\right)$ as $36x^{9+\frac{1}{8}}$, or $36x^{\frac{73}{8}}$. Therefore, $6\sqrt[5]{3^5 x^{45}} \cdot \sqrt[8]{2^8 x} = 36x^{\frac{73}{8}}$. It's given that $6\sqrt[5]{3^5 x^{45}} \cdot \sqrt[8]{2^8 x}$ is equivalent to ax^b; therefore, $a = 36$ and $b = \frac{73}{8}$. It follows that $a + b = 36 + \frac{73}{8}$. Finding a common denominator on the right-hand side of this equation gives $a + b = \frac{288}{8} + \frac{73}{8}$, or $a + b = \frac{361}{8}$. Note that 361/8, 45.12, and 45.13 are examples of ways to enter a correct answer.

QUESTION 22

Choice B is correct. The area, A, of a triangle can be found using the formula $A = \frac{1}{2}bh$, where b is the length of the base of the triangle and h is the height of the triangle. It's given that the triangle is a right triangle. Therefore, its base and height can be represented by the two legs. It's also given that the triangle has sides of length $2\sqrt{2}$, $6\sqrt{2}$, and $\sqrt{80}$ units. Since $\sqrt{80}$ units is the greatest of these lengths, it's the length of the hypotenuse. Therefore, the two legs have lengths $2\sqrt{2}$ and $6\sqrt{2}$ units. Substituting these values for b and h in the formula $A = \frac{1}{2}bh$ gives $A = \frac{1}{2}\left(2\sqrt{2}\right)\left(6\sqrt{2}\right)$, which is equivalent to $A = 6\sqrt{4}$ square units, or $A = 12$ square units.

Choice A is incorrect. This expression represents the perimeter, rather than the area, of the triangle. *Choice C* is incorrect and may result from conceptual or calculation errors. *Choice D* is incorrect and may result from conceptual or calculation errors.

QUESTION 23

Choice D is correct. It's given that $4x^2 + bx - 45$ can be rewritten as $(hx + k)(x + j)$. The expression $(hx + k)(x + j)$ can be rewritten as $hx^2 + jhx + kx + kj$, or $hx^2 + (jh + k)x + kj$. Therefore, $hx^2 + (jh + k)x + kj$ is equivalent to $4x^2 + bx - 45$. It follows that $kj = -45$. Dividing each side of this equation by k yields $j = \frac{-45}{k}$. Since j is an integer, $-\frac{45}{k}$ must be an integer. Therefore, $\frac{45}{k}$ must also be an integer.

Choice A is incorrect and may result from conceptual or calculation errors.
Choice B is incorrect and may result from conceptual or calculation errors.
Choice C is incorrect and may result from conceptual or calculation errors.

QUESTION 24

Choice C is correct. It's given that the graphs of the equations in the given system intersect at exactly one point, (x, y), in the *xy*-plane. Therefore, (x, y) is the only solution to the given system of equations. The given system of equations can be solved by subtracting the second equation, $y = 3x + a$, from the first equation, $y = 2x^2 - 21x + 64$. This yields $y - y = (2x^2 - 21x + 64) - (3x + a)$, or $0 = 2x^2 - 24x + 64 - a$. Since the given system has only one solution, this equation has only one solution. A quadratic equation in the form $rx^2 + sx + t = 0$, where r, s, and t are constants, has one solution if and only if the discriminant, $s^2 - 4rt$, is equal to zero. Substituting 2 for r, -24 for s, and $-a + 64$ for t in the expression $s^2 - 4rt$ yields $(-24)^2 - (4)(2)(64 - a)$. Setting this expression equal to zero yields $(-24)^2 - (4)(2)(64 - a) = 0$, or $8a + 64 = 0$. Subtracting 64 from both sides of this equation yields $8a = -64$. Dividing both sides of this equation by 8 yields $a = -8$. Substituting -8 for a in the equation $0 = 2x^2 - 24x + 64 - a$ yields $0 = 2x^2 - 24x + 64 + 8$, or $0 = 2x^2 - 24x + 72$. Factoring 2 from the right-hand side of this equation yields $0 = 2(x^2 - 12x + 36)$. Dividing both sides of this equation by 2 yields $0 = x^2 - 12x + 36$, which is equivalent to $0 = (x - 6)(x - 6)$, or $0 = (x - 6)^2$. Taking the square root of both sides of this equation yields $0 = x - 6$. Adding 6 to both sides of this equation yields $x = 6$.

Choice A is incorrect. This is the value of a, not x. *Choice B* is incorrect and may result from conceptual or calculation errors. *Choice D* is incorrect and may result from conceptual or calculation errors.

QUESTION 25

Choice C is correct. Since the triangle is an isosceles right triangle, the two sides that form the right angle must be the same length. Let x be the length, in inches, of each of those sides. The Pythagorean theorem states that in a right triangle, $a^2 + b^2 = c^2$, where c is the length of the hypotenuse and a and b are the lengths of the other two sides. Substituting x for a, x for b, and 58 for c in this equation yields $x^2 + x^2 = 58^2$, or $2x^2 = 58^2$. Dividing each side of this equation by 2 yields $x^2 = \frac{58^2}{2}$, or $x^2 = \frac{2 \cdot 58^2}{4}$. Taking the square root of each side of this equation yields two solutions: $x = \frac{58\sqrt{2}}{2}$ and $x = -\frac{58\sqrt{2}}{2}$. The value of x must be positive because it represents a side length. Therefore, $x = \frac{58\sqrt{2}}{2}$, or $x = 29\sqrt{2}$. The perimeter, in inches, of the triangle is $58 + x + x$, or $58 + 2x$. Substituting $29\sqrt{2}$ for x in this expression gives a perimeter, in inches, of $58 + 2(29\sqrt{2})$, or $58 + 58\sqrt{2}$.

Choice A is incorrect. This is the length, in inches, of each of the congruent sides of the triangle, not the perimeter, in inches, of the triangle. *Choice B* is incorrect. This is the sum of the lengths, in inches, of the congruent sides of the triangle, not

the perimeter, in inches, of the triangle. *Choice D* is incorrect and may result from conceptual or calculation errors.

QUESTION 26

Choice D is correct. The equation of a parabola in the *xy*-plane can be written in the form $y=a(x-h)^2+k$, where a is a constant and (h, k) is the vertex of the parabola. If a is positive, the parabola will open upward, and if a is negative, the parabola will open downward. It's given that the parabola has vertex $(9, -14)$. Substituting 9 for h and -14 for k in the equation $y=a(x-h)^2+k$ gives $y=a(x-9)^2-14$, which can be rewritten as $y=a(x-9)(x-9)-14$, or $y=a(x^2-18x+81)-14$. Distributing the factor of a on the right-hand side of this equation yields $y=ax^2-18ax+81a-14$. Therefore, the equation of the parabola, $y=ax^2-18ax+81a-14$, can be written in the form $y=ax^2+bx+c$, where $a=a$, $b=-18a$, and $c=81a-14$. Substituting $-18a$ for b and $81a-14$ for c in the expression $a+b+c$ yields $(a)+(-18a)+(81a-14)$, or $64a-14$. Since the vertex of the parabola, $(9, -14)$, is below the *x*-axis, and it's given that the parabola intersects the *x*-axis at two points, the parabola must open upward. Therefore, the constant a must have a positive value. Setting the expression $64a-14$ equal to the value in choice D yields $64a-14=-12$. Adding 14 to both sides of this equation yields $64a=2$. Dividing both sides of this equation by 64 yields $a=\frac{2}{64}$, which is a positive value. Therefore, if the equation of the parabola is written in the form $y=ax^2+bx+c$, where a, b, and c are constants, the value of $a+b+c$ could be -12.

Choice A is incorrect. If the equation of a parabola with a vertex at $(9, -14)$ is written in the form $y=ax^2+bx+c$, where a, b, and c are constants and $a+b+c=-23$, then the value of a will be negative, which means the parabola will open downward, not upward, and will intersect the *x*-axis at zero points, not two points. *Choice B* is incorrect. If the equation of a parabola with a vertex at $(9, -14)$ is written in the form $y=ax^2+bx+c$, where a, b, and c are constants and $a+b+c=-19$, then the value of a will be negative, which means the parabola will open downward, not upward, and will intersect the *x*-axis at zero points, not two points. *Choice C* is incorrect. If the equation of a parabola with a vertex at $(9, -14)$ is written in the form $y=ax^2+bx+c$, where a, b, and c are constants and $a+b+c=-14$, then the value of a will be 0, which is inconsistent with the equation of a parabola.

QUESTION 27

The correct answer is 5. It's given that $f(x)=-a^x+b$. Substituting $-a^x+b$ for $f(x)$ in the equation $y=f(x)-15$ yields $y=-a^x+b-15$. It's given that the y-intercept of the graph of $y=f(x)-15$ is $\left(0, -\frac{99}{7}\right)$. Substituting 0 for x and $-\frac{99}{7}$ for y in the equation $y=-a^x+b-15$ yields $-\frac{99}{7}=-a^0+b-15$, which is equivalent to $-\frac{99}{7}=-1+b-15$, or $-\frac{99}{7}=b-16$. Adding 16 to both sides of this equation yields $\frac{13}{7}=b$. It's given that the product of a and b is $\frac{65}{7}$, or $ab=\frac{65}{7}$. Substituting $\frac{13}{7}$ for b in this equation yields $(a)\left(\frac{13}{7}\right)=\frac{65}{7}$. Dividing both sides of this equation by $\frac{13}{7}$ yields $a=5$.

Math

Module 2
(27 questions)

QUESTION 1

Choice B is correct. For the given line graph, the estimated number of chipmunks is represented on the vertical axis. The greatest estimated number of chipmunks in the state park is indicated by the greatest height in the line graph. This height is achieved when the year is 1994.

Choice A is incorrect and may result from conceptual errors. *Choice C* is incorrect and may result from conceptual errors. *Choice D* is incorrect and may result from conceptual errors.

QUESTION 2

Choice B is correct. It's given that the fish swam $5{,}104$ yards and that 1 mile is equal to $1{,}760$ yards. Therefore, the fish swam $5{,}104 \text{ yards}\left(\frac{1 \text{ mile}}{1{,}760 \text{ yards}}\right)$, which is equivalent to $\frac{5{,}104}{1{,}760}$ miles, or 2.9 miles.

Choice A is incorrect and may result from conceptual or calculation errors. *Choice C* is incorrect and may result from conceptual or calculation errors. *Choice D* is incorrect and may result from conceptual or calculation errors.

QUESTION 3

Choice C is correct. The given expression shows subtraction of two like terms. The two terms can be subtracted as follows: $12x^3 - 5x^3 = (12-5)x^3$, or $7x^3$.

Choice A is incorrect and may result from conceptual or calculation errors. *Choice B* is incorrect. This is the result of adding, not subtracting, the two like terms. *Choice D* is incorrect and may result from conceptual or calculation errors.

QUESTION 4

Choice A is correct. The second equation in the given system defines the value of x as $5y$. Substituting $5y$ for x into the first equation yields $5y+y=18$ or $6y=18$. Dividing each side of this equation by 6 yields $y=3$. Substituting 3 for y in the second equation yields $5(3)=x$ or $x=15$. Therefore, the solution (x, y) to the given system of equations is $(15, 3)$.

Choice B is incorrect. Substituting 16 for x and 2 for y in the second equation yields $5(2)=16$, which is not true. Therefore, $(16, 2)$ is not a solution to the given system of equations. *Choice C* is incorrect. Substituting 17 for x and 1 for y in the second equation yields $5(1)=17$, which is not true. Therefore, $(17, 1)$ is not a solution to the given system of equations. *Choice D* is incorrect. Substituting 18 for x and 0 for y in the second equation yields $5(0)=18$, which is not true. Therefore, $(18, 0)$ is not a solution to the given system of equations.

QUESTION 5

Choice A is correct. The given point, $(8, 2)$, is located in the first quadrant in the *xy*-plane. The system of inequalities in choice A represents all the points in the first quadrant in the *xy*-plane. Therefore, $(8, 2)$ is a solution to the system of inequalities in choice A.

Alternate approach: Substituting 8 for x in the first inequality in choice A, $x>0$, yields $8>0$, which is true. Substituting 2 for y in the second inequality in choice A, $y>0$, yields $2>0$, which is true. Since the coordinates of the point $(8, 2)$ make the inequalities $x>0$ and $y>0$ true, the point $(8, 2)$ is a solution to the system of inequalities consisting of $x>0$ and $y>0$.

Choice B is incorrect. This system of inequalities represents all the points in the fourth quadrant, not the first quadrant, in the *xy*-plane. *Choice C* is incorrect. This system of inequalities represents all the points in the second quadrant, not the first quadrant, in the *xy*-plane. *Choice D* is incorrect. This system of inequalities represents all the points in the third quadrant, not the first quadrant, in the *xy*-plane.

QUESTION 6

The correct answer is 15 or -5. By the definition of absolute value, if $|x-5|=10$, then $x-5=10$ or $x-5=-10$. Adding 5 to both sides of the first equation yields $x=15$. Adding 5 to both sides of the second equation yields $x=-5$. Thus, the given equation has two possible solutions, 15 and -5. Note that 15 and –5 are examples of ways to enter a correct answer.

QUESTION 7

The correct answer is 50. It's given that the function f gives the total number of people on a company retreat with x managers. It's also given that 7 managers are on the company retreat. Substituting 7 for x in the given function yields $f(7)=7(7)+1$, or $f(7)=50$. Therefore, there are a total of 50 people on a company retreat with 7 managers.

QUESTION 8

Choice B is correct. It's given that $h(x)=x^2-3$. Each table gives 1, 2, and 3 as the three given values of x. Substituting 1 for x in the equation $h(x)=x^2-3$ yields $h(1)=(1)^2-3$, or $h(1)=-2$. Substituting 2 for x in the equation $h(x)=x^2-3$ yields $h(2)=(2)^2-3$, or $h(2)=1$. Finally, substituting 3 for x in the equation $h(x)=x^2-3$ yields $h(3)=(3)^2-3$, or $h(3)=6$. Therefore, $h(x)$ is -2 when x is 1, $h(x)$ is 1 when x is 2, and $h(x)$ is 6 when x is 3. Choice B is a table with these values of x and their corresponding values of $h(x)$.

Choice A is incorrect. This is a table of values for the function $h(x)=x+3$, not $h(x)=x^2-3$. *Choice C* is incorrect. This is a table of values for the function $h(x)=2x-3$, not $h(x)=x^2-3$. *Choice D* is incorrect and may result from conceptual or calculation errors.

QUESTION 9

Choice D is correct. The value of $f(0)$ is the value of $f(x)$ when $x=0$. Substituting 0 for x in the given function yields $f(0)=270(0.1)^0$, or $f(0)=270(1)$, which is equivalent to $f(0)=270$. Therefore, the value of $f(0)$ is 270.

Choice A is incorrect. This is the value of x, not $f(x)$. *Choice B* is incorrect and may result from conceptual or calculation errors. *Choice C* is incorrect. This is the value of $f(1)$, not $f(0)$.

QUESTION 10

Choice A is correct. It's given that the estimate for the proportion of the population that has the characteristic is 0.49 with an associated margin of error of 0.04. Subtracting the margin of error from the estimate and adding the margin of error to the estimate gives an interval of plausible values for the true proportion of the population that has the characteristic. Therefore, it's plausible that the proportion of the population that has this characteristic is between 0.45 and 0.53.

Choice B is incorrect. A value less than 0.45 is outside the interval of plausible values for the proportion of the population that has the characteristic. *Choice C* is incorrect. The value 0.49 is an estimate for the proportion based on this sample. However, since the margin of error for this estimate is known, the most appropriate conclusion is not that the proportion is exactly one value but instead lies in an interval of plausible values. *Choice D* is incorrect. A value greater than 0.53 is outside the interval of plausible values for the proportion of the population that has the characteristic.

QUESTION 11

Choice A is correct. It's given that the truck can tow a trailer if the combined weight of the trailer and the boxes it contains is no more than $4{,}600$ pounds. If the trailer has a weight of 500 pounds and each box weighs 120 pounds, the

expression $500+120b$, where b is the number of boxes, gives the combined weight of the trailer and the boxes. Since the combined weight must be no more than $4{,}600$ pounds, the possible numbers of boxes the truck can tow are given by the inequality $500+120b \le 4{,}600$. Subtracting 500 from both sides of this inequality yields $120b \le 4{,}100$. Dividing both sides of this inequality by 120 yields $b \le \frac{205}{6}$, or b is less than or equal to approximately 34.17. Since the number of boxes, b, must be a whole number, the maximum number of boxes the truck can tow is the greatest whole number less than 34.17, which is 34.

Choice B is incorrect. Towing the trailer and 35 boxes would yield a combined weight of $4{,}700$ pounds, which is greater than $4{,}600$ pounds. *Choice C* is incorrect. Towing the trailer and 38 boxes would yield a combined weight of $5{,}060$ pounds, which is greater than $4{,}600$ pounds. *Choice D* is incorrect. Towing the trailer and 39 boxes would yield a combined weight of $5{,}180$ pounds, which is greater than $4{,}600$ pounds.

QUESTION 12

Choice B is correct. Multiplying each side of the given equation by -16 yields $64x^2+112x=576$. To complete the square, adding 49 to each side of this equation yields $64x^2+112x+49=576+49$, or $(8x+7)^2=625$. Taking the square root of each side of this equation yields two equations: $8x+7=25$ and $8x+7=-25$. Subtracting 7 from each side of the equation $8x+7=25$ yields $8x=18$. Dividing each side of this equation by 8 yields $x=\frac{18}{8}$, or $x=\frac{9}{4}$. Therefore, $\frac{9}{4}$ is a solution to the given equation. Subtracting 7 from each side of the equation $8x+7=-25$ yields $8x=-32$. Dividing each side of this equation by 8 yields $x=-4$. Therefore, the given equation has two solutions, $\frac{9}{4}$ and -4. Since $\frac{9}{4}$ is positive, it follows that $\frac{9}{4}$ is the positive solution to the given equation.

Alternate approach: Adding $4x^2$ and $7x$ to each side of the given equation yields $0=4x^2+7x-36$. The right-hand side of this equation can be rewritten as $4x^2+16x-9x-36$. Factoring out the common factor of $4x$ from the first two terms of this expression and the common factor of -9 from the second two terms yields $4x(x+4)-9(x+4)$. Factoring out the common factor of $(x+4)$ from these two terms yields the expression $(4x-9)(x+4)$. Since this expression is equal to 0, it follows that either $4x-9=0$ or $x+4=0$. Adding 9 to each side of the equation $4x-9=0$ yields $4x=9$. Dividing each side of this equation by 4 yields $x=\frac{9}{4}$. Therefore, $\frac{9}{4}$ is a positive solution to the given equation. Subtracting 4 from each side of the equation $x+4=0$ yields $x=-4$. Therefore, the given equation has two solutions, $\frac{9}{4}$ and -4. Since $\frac{9}{4}$ is positive, it follows that $\frac{9}{4}$ is the positive solution to the given equation.

Choice A is incorrect. Substituting $\frac{7}{4}$ for x in the given equation yields $-\frac{49}{2}=-36$, which is false. *Choice C* is incorrect. Substituting 4 for x in the given equation yields $-92=-36$, which is false. *Choice D* is incorrect. Substituting 7 for x in the given equation yields $-245=-36$, which is false.

QUESTION 13

The correct answer is $\frac{3}{10}$. It's given that there are a total of 100 tiles of equal area, which is the total number of possible outcomes. According to the table, there are a total of 30 red tiles. The probability of an event occurring is the ratio of the number of favorable outcomes to the total number of possible outcomes. By definition, the probability of selecting a red tile is given by $\frac{30}{100}$, or $\frac{3}{10}$. Note that 3/10 and .3 are examples of ways to enter a correct answer.

QUESTION 14

The correct answer is 2. It's given that function f is defined by $f(x)=2x+3$. Therefore, the equation representing the graph of $y=f(x)$ in the *xy*-plane is $y=2x+3$, and the graph is a line. For a linear equation in the form $y=mx+b$, m represents the slope of the line. Since the value of m in the equation $y=2x+3$ is 2, the slope of the line defined by function f is 2. It's given that line j is parallel to the line defined by function f. The slopes of parallel lines are equal. Therefore, the slope of line j is also 2.

QUESTION 15

Choice A is correct. It's given that a radio show stated that 3 times as many people voted in favor of the proposal as people who voted against it. Let x represent the number of people who voted against the proposal. It follows that $3x$ is the number of people who voted in favor of the proposal and $3x-x$, or $2x$, is how many more people voted in favor of the proposal than voted against it. It's also given that a social media post reported that $15{,}000$ more people voted in favor of the proposal than voted against it. Thus, $2x=15{,}000$. Since $2x=15{,}000$, the value of x must be half of $15{,}000$, or $7{,}500$. Therefore, $7{,}500$ people voted against the proposal.

Choice B is incorrect. This is how many more people voted in favor of the proposal than voted against it, not the number of people who voted against the proposal. *Choice C* is incorrect. This is the number of people who voted in favor of the proposal, not the number of people who voted against the proposal. *Choice D* is incorrect and may result from conceptual or calculation errors.

QUESTION 16

Choice C is correct. Vertical angles, which are angles that are opposite each other when two lines intersect, are congruent. The figure shows that lines t and m intersect. It follows that the angle with measure x° and the angle with measure y° are vertical angles, so $x=y$. It's given that $x=6k+13$ and $y=8k-29$. Substituting $6k+13$ for x and $8k-29$ for y in the equation $x=y$ yields $6k+13=8k-29$. Subtracting $6k$ from both sides of this equation yields $13=2k-29$. Adding 29 to both sides of this equation yields $42=2k$, or $2k=42$. Dividing both sides of this equation by 2 yields $k=21$. It's given that lines m and n are parallel, and the figure shows that lines m and n are intersected by a transversal, line t. If two parallel lines are intersected by a transversal, then the same-side interior angles are supplementary. It follows that the same-side interior

angles with measures $y°$ and $z°$ are supplementary, so $y+z=180$. Substituting $8k-29$ for y in this equation yields $8k-29+z=180$. Substituting 21 for k in this equation yields $8(21)-29+z=180$, or $139+z=180$. Subtracting 139 from both sides of this equation yields $z=41$. Therefore, the value of z is 41.

Choice A is incorrect and may result from conceptual or calculation errors. *Choice B* is incorrect. This is the value of k, not z. *Choice D* is incorrect. This is the value of x or y, not z.

QUESTION 17

Choice B is correct. A linear equation in one variable has no solution if and only if the equation is false; that is, when there is no value of x that produces a true statement. It's given that in the equation $-3x+21px=84$, p is a constant and the equation has no solution for x. Therefore, the value of the constant p is one that results in a false equation. Factoring out the common factor of $-3x$ on the left-hand side of the given equation yields $-3x(1-7p)=84$. Dividing both sides of this equation by -3 yields $x(1-7p)=-28$. Dividing both sides of this equation by $(1-7p)$ yields $x=\frac{-28}{1-7p}$. This equation is false if and only if $1-7p=0$. Adding $7p$ to both sides of $1-7p=0$ yields $1=7p$. Dividing both sides of this equation by 7 yields $\frac{1}{7}=p$. It follows that the equation $x=\frac{-28}{1-7p}$ is false if and only if $p=\frac{1}{7}$. Therefore, the given equation has no solution if and only if the value of p is $\frac{1}{7}$.

Choice A is incorrect and may result from conceptual or calculation errors. *Choice C* is incorrect and may result from conceptual or calculation errors. *Choice D* is incorrect and may result from conceptual or calculation errors.

QUESTION 18

Choice D is correct. It's given that $f(x)=(x-10)(x+13)$, which can be rewritten as $f(x)=x^2+3x-130$. Since the coefficient of the x^2-term is positive, the graph of $y=f(x)$ in the *xy*-plane opens upward and reaches its minimum value at its vertex. The *x*-coordinate of the vertex is the value of x such that $f(x)$ reaches its minimum. For an equation in the form $f(x)=ax^2+bx+c$, where a, b, and c are constants, the *x*-coordinate of the vertex is $-\frac{b}{2a}$. For the equation $f(x)=x^2+3x-130$, $a=1$, $b=3$, and $c=-130$. It follows that the *x*-coordinate of the vertex is $-\frac{3}{2(1)}$, or $-\frac{3}{2}$. Therefore, $f(x)$ reaches its minimum when the value of x is $-\frac{3}{2}$.

Alternate approach: The value of x for the vertex of a parabola is the *x*-value of the midpoint between the two *x*-intercepts of the parabola. Since it's given that $f(x)=(x-10)(x+13)$, it follows that the two *x*-intercepts of the graph of $y=f(x)$ in the *xy*-plane occur when $x=10$ and $x=-13$, or at the points $(10, 0)$ and $(-13, 0)$. The midpoint between two points, (x_1, y_1) and (x_2, y_2), is $\left(\frac{x_1+x_2}{2}, \frac{y_1+y_2}{2}\right)$. Therefore, the midpoint between $(10, 0)$ and $(-13, 0)$ is $\left(\frac{10+(-13)}{2}, \frac{0+0}{2}\right)$, or $\left(-\frac{3}{2}, 0\right)$. It follows that $f(x)$ reaches its minimum when the value of x is $-\frac{3}{2}$.

Choice A is incorrect. This is the *y*-coordinate of the *y*-intercept of the graph of $y=f(x)$ in the *xy*-plane. *Choice B* is incorrect. This is one of the *x*-coordinates of the *x*-intercepts of the graph of $y=f(x)$ in the *xy*-plane. *Choice C* is incorrect and may result from conceptual or calculation errors.

QUESTION 19

Choice A is correct. The graph of a quadratic equation in the form $y=a(x-h)^2+k$, where a, h, and k are positive constants, is a parabola that opens upward with vertex (h, k). The given function $f(x)=\frac{1}{9}(x-7)^2+3$ is in the form $y=a(x-h)^2+k$, where $y=f(x)$, $a=\frac{1}{9}$, $h=7$, and $k=3$. Therefore, the graph of $y=f(x)$ is a parabola that opens upward with vertex $(7, 3)$. Since the parabola opens upward, the vertex is the lowest point on the graph. It follows that the *y*-coordinate of the vertex of the graph of $y=f(x)$ is the minimum value of $f(x)$. Therefore, the minimum value of $f(x)$ is 3. It's given that $f(x)=\frac{1}{9}(x-7)^2+3$ represents the metal ball's height above the ground, in inches, x seconds after it started moving on a track. Therefore, the best interpretation of the vertex of the graph of $y=f(x)$ is that the metal ball's minimum height was 3 inches above the ground.

Choice B is incorrect and may result from conceptual or calculation errors.
Choice C is incorrect and may result from conceptual or calculation errors.
Choice D is incorrect and may result from conceptual or calculation errors.

QUESTION 20

The correct answer is $\frac{15}{17}$. It's given that angle J is the right angle in triangle JKL. Therefore, the acute angles of triangle JKL are angle K and angle L. The hypotenuse of a right triangle is the side opposite its right angle. Therefore, the hypotenuse of triangle JKL is side KL. The cosine of an acute angle in a right triangle is the ratio of the length of the side adjacent to the angle to the length of the hypotenuse. It's given that $\cos(K)=\frac{24}{51}$. This can be written as $\cos(K)=\frac{8}{17}$. Since the cosine of angle K is a ratio, it follows that the length of the side adjacent to angle K is $8n$ and the length of the hypotenuse is $17n$, where n is a constant. Therefore, $JK=8n$ and $KL=17n$. The Pythagorean theorem states that in a right triangle, the square of the length of the hypotenuse is equal to the sum of the squares of the lengths of the other two sides. For triangle JKL, it follows that $(JK)^2+(JL)^2=(KL)^2$. Substituting $8n$ for JK and $17n$ for KL yields $(8n)^2+(JL)^2=(17n)^2$. This is equivalent to $64n^2+(JL)^2=289n^2$. Subtracting $64n^2$ from each side of this equation yields $(JL)^2=225n^2$. Taking the square root of each side of this equation yields $JL=15n$. Since $\cos(L)=\frac{JL}{KL}$, it follows that $\cos(L)=\frac{15n}{17n}$, which can be rewritten as $\cos(L)=\frac{15}{17}$. Note that 15/17, .8824, .8823, and 0.882 are examples of ways to enter a correct answer.

QUESTION 21

The correct answer is 51. A quadratic equation of the form $ax^2+bx+c=0$, where a, b, and c are constants, has no real solution if and only if its discriminant, $-4ac+b^2$, is negative. In the given equation, $a=-1$ and $c=-676$. Substituting -1 for a and -676 for c in this expression yields a discriminant of $b^2-4(-1)(-676)$, or $b^2-2{,}704$. Since this value must be negative, $b^2-2{,}704<0$, or $b^2<2{,}704$. Taking the positive square root of each side of this inequality yields $b<52$. Since b is a positive integer, and the greatest integer less than 52 is 51, the greatest possible value of b is 51.

QUESTION 22

Choice A is correct. A solution to a system of equations must satisfy each equation in the system. It follows that if an ordered pair (x, y) is a solution to the system, the point (x, y) lies on the graph in the *xy*-plane of each equation in the system. The only point that lies on each graph of the system of two linear equations shown is their intersection point $(8, 2)$. It follows that if a new graph of three linear equations is created using the system of equations shown and the graph of $x+4y=-16$, this system has either zero solutions or one solution, the point $(8, 2)$. Substituting 8 for x and 2 for y in the equation $x+4y=-16$ yields $8+4(2)=-16$, or $16=-16$. Since this equation is not true, the point $(8, 2)$ does not lie on the graph of $x+4y=-16$. Therefore, $(8, 2)$ is not a solution to the system of three equations. It follows that there are zero solutions to this system.

Choice B is incorrect and may result from conceptual or calculation errors.
Choice C is incorrect and may result from conceptual or calculation errors.
Choice D is incorrect and may result from conceptual or calculation errors.

QUESTION 23

Choice C is correct. For a function of the form $f(x)=a(r)^{\frac{x}{k}}$, where a, r, and k are constants and $r<1$, the value of $f(x)$ decreases by $100(1-r)\%$ for every increase of x by k. In the given function, $a=5{,}470$, $r=0.64$, and $k=12$. Therefore, for the given function, the value of $f(x)$ decreases by $100(1-0.64)\%$, or 36%, for every increase of x by 12. Since $f(x)$ represents the value, in dollars, of the equipment after x months of use, it follows that the value of the equipment decreases every 12 months by 36% of its value the preceding 12 months. Since there are 12 months in a year, the value of the equipment decreases each year by 36% of its value the preceding year. Thus, the value of p is 36.

Choice A is incorrect and may result from conceptual or calculation errors.
Choice B is incorrect and may result from conceptual or calculation errors.
Choice D is incorrect and may result from conceptual or calculation errors.

QUESTION 24

Choice C is correct. The median of a data set with an odd number of values, in ascending or descending order, is the middle value of the data set, and the range of a data set is the positive difference between the maximum and minimum values

in the data set. Since the dot plot shown gives the values in data set A in ascending order and there are 15 values in the data set, the eighth value in data set A, 23, is the median. The maximum value in data set A is 26 and the minimum value is 22, so the range of data set A is $26-22$, or 4. It's given that data set B is created by adding 56 to each of the values in data set A. Increasing each of the 15 values in data set A by 56 will also increase its median value by 56 making the median of data set B 79. Increasing each value of data set A by 56 does not change the range, since the maximum value of data set B is $26+56$, or 82, and the minimum value is $22+56$, or 78, making the range of data set B $82-78$, or 4. Therefore, the median of data set B is greater than the median of data set A, and the range of data set B is equal to the range of data set A.

Choice A is incorrect and may result from conceptual or calculation errors. *Choice B* is incorrect and may result from conceptual or calculation errors. *Choice D* is incorrect and may result from conceptual or calculation errors.

QUESTION 25

Choice D is correct. The graph in the *xy*-plane of an equation of the form $(x-h)^2+(y-k)^2=r^2$ is a circle with center (h, k) and a radius of length r. It's given that circle A is represented by $x^2+(y-1)^2=49$, which can be rewritten as $x^2+(y-1)^2=7^2$. Therefore, circle A has center $(0, 1)$ and a radius of length 7. Shifting circle A down two units is a rigid vertical translation of circle A that does not change its size or shape. Since circle B is obtained by shifting circle A down two units, it follows that circle B has the same radius as circle A, and for each point (x, y) on circle A, the point $(x, y-2)$ lies on circle B. Moreover, if (h, k) is the center of circle A, then $(h, k-2)$ is the center of circle B. Therefore, circle B has a radius of 7 and the center of circle B is $(0, 1-2)$, or $(0, -1)$. Thus, circle B can be represented by the equation $x^2+(y+1)^2=7^2$, or $x^2+(y+1)^2=49$.

Choice A is incorrect. This is the equation of a circle obtained by shifting circle A right 2 units. *Choice B* is incorrect. This is the equation of a circle obtained by shifting circle A up 2 units. *Choice C* is incorrect. This is the equation of a circle obtained by shifting circle A left 2 units.

QUESTION 26

Choice B is correct. Let x represent the side length, in cm, of each square base. If the two prisms are glued together along a square base, the resulting prism has a surface area equal to twice the surface area of one of the prisms, minus the area of the two square bases that are being glued together, which yields $2K-2x^2$ cm^2. It's given that this resulting surface area is equal to $\frac{92}{47}K$ cm^2, so $2K-2x^2=\frac{92}{47}K$. Subtracting $\frac{92}{47}K$ from both sides of this equation yields $2K-\frac{92}{47}K-2x^2=0$. This equation can be rewritten by multiplying $2K$ on the left-hand side by $\frac{47}{47}$, which yields $\frac{94}{47}K-\frac{92}{47}K-2x^2=0$, or $\frac{2}{47}K-2x^2=0$. Adding $2x^2$ to both sides of this equation yields $\frac{2}{47}K=2x^2$. Multiplying both sides of this equation by $\frac{47}{2}$ yields $K=47x^2$. The surface area K, in cm^2, of each rectangular prism is equivalent to the sum of the areas of the two square bases and the areas of the four lateral

faces. Since the height of each rectangular prism is 90 cm and the side length of each square base is x cm, it follows that the area of each square base is x^2 cm^2 and the area of each lateral face is $90x$ cm^2. Therefore, the surface area of each rectangular prism can be represented by the expression $2x^2+4(90x)$, or $2x^2+360x$. Substituting this expression for K in the equation $K=47x^2$ yields $2x^2+360x=47x^2$. Subtracting $2x^2$ and $360x$ from both sides of this equation yields $0=45x^2-360x$. Factoring x from the right-hand side of this equation yields $0=x(45x-360)$. Applying the zero product property, it follows that $x=0$ and $45x-360=0$. Adding 360 to both sides of the equation $45x-360=0$ yields $45x=360$. Dividing both sides of this equation by 45 yields $x=8$. Since a side length of a rectangular prism can't be 0, the length of each square base is 8 cm.

Choice A is incorrect and may result from conceptual or calculation errors.
Choice C is incorrect and may result from conceptual or calculation errors.
Choice D is incorrect and may result from conceptual or calculation errors.

QUESTION 27

The correct answer is 600. It's given that 210 is $p\%$ greater than 30. It follows that $210=\left(1+\frac{p}{100}\right)(30)$. Dividing both sides of this equation by 30 yields $7=1+\frac{p}{100}$. Subtracting 1 from both sides of this equation yields $6=\frac{p}{100}$. Multiplying both sides of this equation by 100 yields $p=600$. Therefore, the value of p is 600.

CollegeBoard SAT®

Scoring Your Paper SAT Practice Test #4

IMPORTANT: *This guide is for students who completed a paper version of the digital SAT practice test. The scoring method used for this nondigital version isn't exactly the same as the digital version.*

1 Total Score 400–1600 Scale	**Total Score**	
2 Section Scores 200–800 Scale	**Reading and Writing**	**Math**
	Modules 1 & 2	**Modules 1 & 2**

Congratulations on completing an SAT® practice test.
To score your test, follow the instructions in this guide.

Scores Overview

Each assessment in the SAT Suite (SAT, PSAT/NMSQT®, PSAT™ 10, and PSAT™ 8/9) reports test scores on a common scale.

For more details about scores, visit **sat.org/scores**.

The College Board Assessment Design & Development team developed the practice tests using the same processes and review standards they used when developing the actual SAT.

How to Calculate Your Practice Test Scores

The worksheets on pages 4 and 5 help you calculate your test scores.

GET SET UP

1.

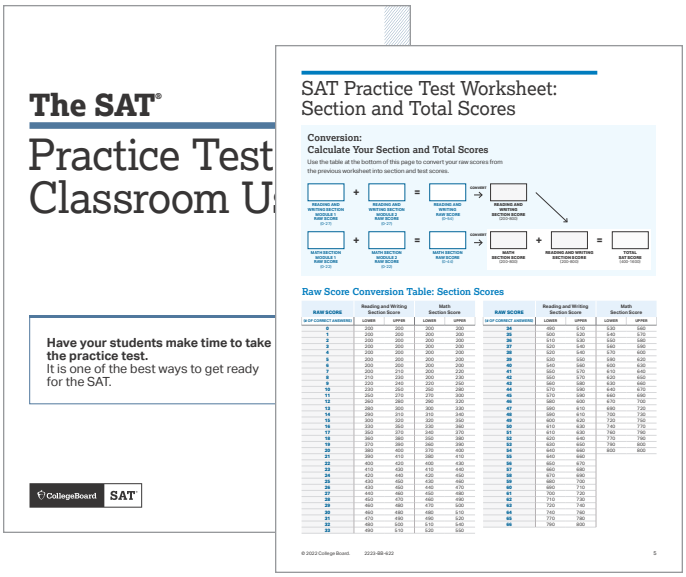

In addition to your practice test, you'll need the conversion tables and answer key at the end of this guide.

SCORE YOUR PRACTICE TEST

2.

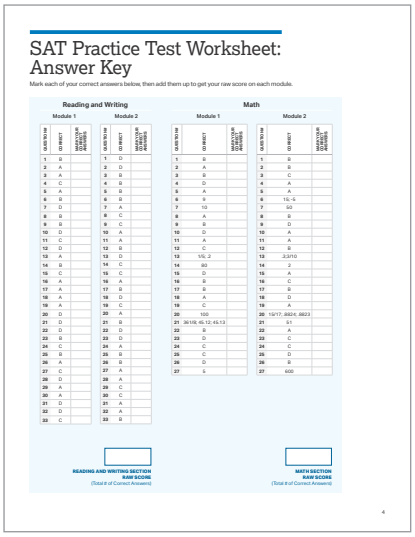

Compare your answers to the answer key on page 4, and count your total correct answers for each section. Write the number of correct answers for each section in the answer key at the bottom of that section.

CALCULATE YOUR SCORES

3.

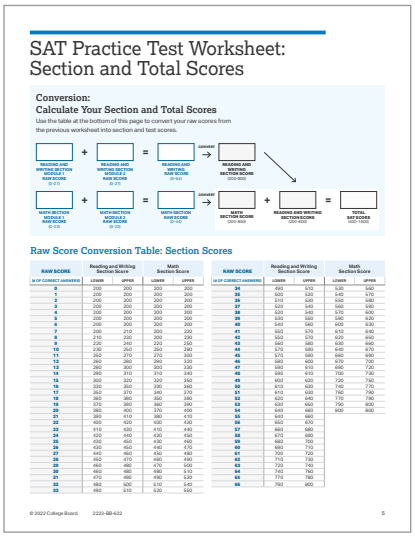

Using your marked-up answer key and the conversion tables, follow the directions on page 5 to get your section and test scores.

Get Section and Total Scores

Your total score on an SAT practice test is the sum of your scores in the modules for both the Reading and Writing and Math sections. To get your total score, you'll convert what we call the "raw score" for each section—the number of questions you got right in that section—into the "scaled score" for that section, and then calculate the total score.

GET YOUR READING AND WRITING SECTION SCORE

Calculate your SAT Reading and Writing section score (it's on a scale of 200–800).

1. Use the answer key on page 4 to count the number of correct answers you got on module 1 and module 2.
2. To determine your Reading and Writing raw score, add the number of correct answers you got on module 1 and module 2.
3. Use the Raw Score Conversion Table: Section Scores on page 5 to turn your raw score into your Reading and Writing section score.

GET YOUR MATH SECTION SCORE

Calculate your SAT Math section score (it's on a scale of 200–800).

1. Use the answer key on page 4 to count the number of correct answers you got on module 1 and module 2.
2. To determine your Math raw score, add the number of correct answers you got on module 1 and module 2.
3. Use the Raw Score Conversion Table: Section Scores on page 5 to turn your raw score into your Math section score.

GET YOUR TOTAL SCORE

Add your Reading and Writing section score to your Math section score. The result is your total score on the SAT practice test, on a scale of 400–1600.

1 Total Score 400–1600 Scale	**Total Score**	
2 Section Scores 200–800 Scale	**Reading and Writing**	**Math**
	Modules 1 & 2	**Modules 1 & 2**

Your total score on the SAT practice test is the sum of your Reading and Writing section score and your Math section score.

Use the worksheets on pages 4 and 5 to calculate your section and total scores.

SAT Practice Test Worksheet: Answer Key

Mark each of your correct answers below, then add them up to get your raw score on each module.

Reading and Writing

Module 1

QUESTION #	CORRECT	MARK YOUR CORRECT ANSWERS
1	B	
2	A	
3	A	
4	C	
5	A	
6	B	
7	D	
8	B	
9	B	
10	D	
11	C	
12	D	
13	A	
14	B	
15	C	
16	A	
17	A	
18	A	
19	A	
20	D	
21	D	
22	D	
23	B	
24	C	
25	B	
26	A	
27	C	
28	D	
29	A	
30	A	
31	D	
32	D	
33	C	

Module 2

QUESTION #	CORRECT	MARK YOUR CORRECT ANSWERS
1	D	
2	D	
3	B	
4	B	
5	B	
6	B	
7	A	
8	C	
9	C	
10	A	
11	A	
12	B	
13	D	
14	C	
15	C	
16	A	
17	B	
18	D	
19	C	
20	A	
21	B	
22	D	
23	D	
24	A	
25	B	
26	B	
27	A	
28	A	
29	C	
30	C	
31	A	
32	A	
33	B	

READING AND WRITING SECTION RAW SCORE
(Total # of Correct Answers)

Math

Module 1

QUESTION #	CORRECT	MARK YOUR CORRECT ANSWERS
1	B	
2	A	
3	B	
4	D	
5	A	
6	9	
7	10	
8	A	
9	B	
10	D	
11	A	
12	C	
13	1/5; .2	
14	80	
15	D	
16	B	
17	B	
18	A	
19	C	
20	100	
21	361/8; 45.12; 45.13	
22	B	
23	D	
24	C	
25	C	
26	D	
27	5	

Module 2

QUESTION #	CORRECT	MARK YOUR CORRECT ANSWERS
1	B	
2	B	
3	C	
4	A	
5	A	
6	15; -5	
7	50	
8	B	
9	D	
10	A	
11	A	
12	B	
13	.3; 3/10	
14	2	
15	A	
16	C	
17	B	
18	D	
19	A	
20	15/17; .8824; .8823	
21	51	
22	A	
23	C	
24	C	
25	D	
26	B	
27	600	

MATH SECTION RAW SCORE
(Total # of Correct Answers)

SAT Practice Test Worksheet: Section and Total Scores

Conversion: Calculate Your Section and Total Scores

Use the table at the bottom of this page to convert your raw scores from the previous worksheet into section and test scores.

READING AND WRITING SECTION MODULE 1 RAW SCORE (0–27) + READING AND WRITING SECTION MODULE 2 RAW SCORE (0–27) = READING AND WRITING RAW SCORE (0–54) CONVERT → READING AND WRITING SECTION SCORE (200–800)

MATH SECTION MODULE 1 RAW SCORE (0–22) + MATH SECTION MODULE 2 RAW SCORE (0–22) = MATH SECTION RAW SCORE (0–44) CONVERT → MATH SECTION SCORE (200–800) + READING AND WRITING SECTION SCORE (200–800) = TOTAL SAT SCORE (400–1600)

Raw Score Conversion Table: Section Scores

RAW SCORE	Reading and Writing Section Score		Math Section Score	
(# OF CORRECT ANSWERS)	LOWER	UPPER	LOWER	UPPER
0	200	200	200	200
1	200	200	200	200
2	200	200	200	200
3	200	200	200	200
4	200	200	200	200
5	200	200	200	200
6	200	200	200	200
7	200	210	200	220
8	210	230	200	230
9	220	240	220	250
10	230	250	250	280
11	250	270	270	300
12	260	280	290	320
13	280	300	300	330
14	290	310	310	340
15	300	320	320	350
16	330	350	330	360
17	350	370	340	370
18	360	380	350	380
19	370	390	360	390
20	380	400	370	400
21	390	410	380	410
22	400	420	400	430
23	410	430	410	440
24	420	440	420	450
25	430	450	430	460
26	430	450	440	470
27	440	460	450	480
28	450	470	460	490
29	460	480	470	500
30	460	480	480	510
31	470	490	490	520
32	480	500	510	540
33	490	510	520	550

RAW SCORE	Reading and Writing Section Score		Math Section Score	
(# OF CORRECT ANSWERS)	LOWER	UPPER	LOWER	UPPER
34	490	510	530	560
35	500	520	540	570
36	510	530	550	580
37	520	540	560	590
38	520	540	570	600
39	530	550	590	620
40	540	560	600	630
41	550	570	610	640
42	550	570	620	650
43	560	580	630	660
44	570	590	640	670
45	570	590	660	690
46	580	600	670	700
47	590	610	690	720
48	590	610	700	730
49	600	620	720	750
50	610	630	740	770
51	610	630	760	790
52	620	640	770	790
53	630	650	790	800
54	640	660	800	800
55	640	660		
56	650	670		
57	660	680		
58	670	690		
59	680	700		
60	690	710		
61	700	720		
62	710	730		
63	720	740		
64	740	760		
65	770	780		
66	790	800		

© 2022 College Board.